Maths Activity Mat

⑤

Section 1

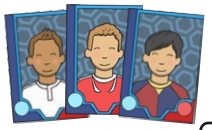

Jed had 22 football stickers.

Jamie had double that.

How many stickers did Jamie have?

Section 2

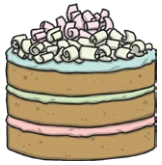

I buy a packet of cakes for £2.

How much would 7 packets cost?

Section 3

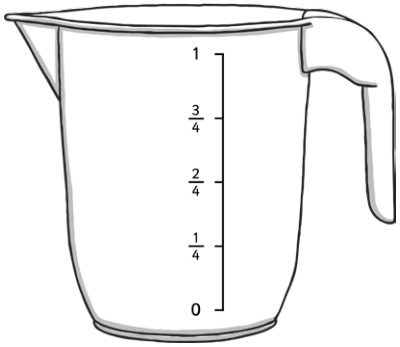

Colour in the juice to show the jug is $\frac{3}{4}$ full.

Section 4

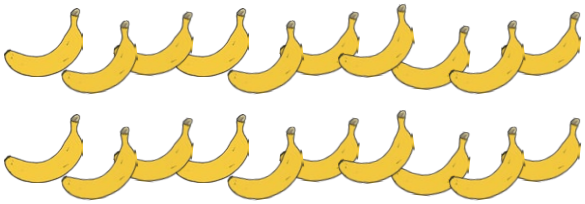

Share these bananas equally into 4 groups.

How many bananas in each group?

Section 5

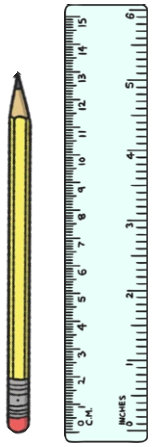

How long is the pencil?

Section 6

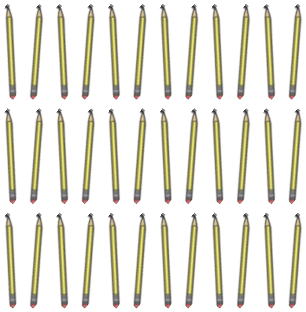

How many lots of 12 are there in 36?

Section 7

Maya is 15 years old.

Her sister is 4 years older.

How old is her sister?

Section 8

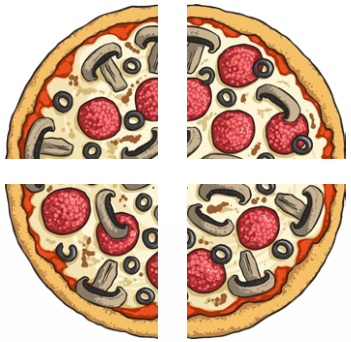

20 tomatoes were shared equally onto each slice.

How many tomatoes were on each slice?

twinkl.co.uk

Maths Activity Mat: 5

Answers

Section 1

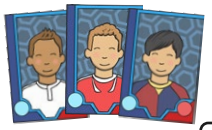

Jed had 22 football stickers.

Jamie had double that.

How many stickers did Jamie have?

44

Section 2

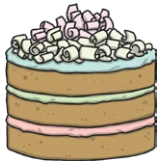

I buy a packet of cakes for £2.

How much would 7 packets cost?

£14

Section 3

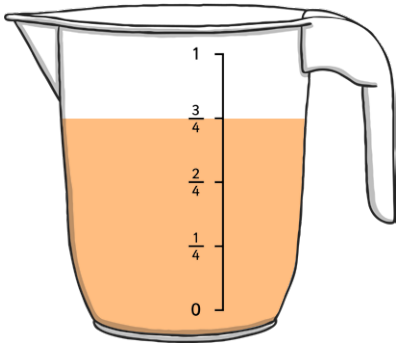

Colour in the juice to show the jug is $\frac{3}{4}$ full.

Section 4

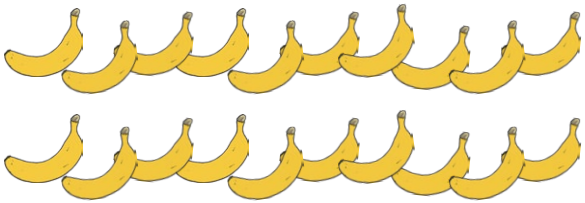

Share these bananas equally into 4 groups.

How many bananas in each group?

5

Section 5

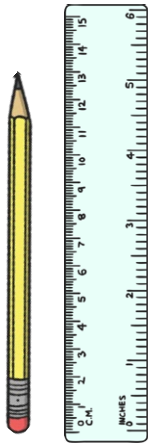

How long is the pencil?

13cm

Section 6

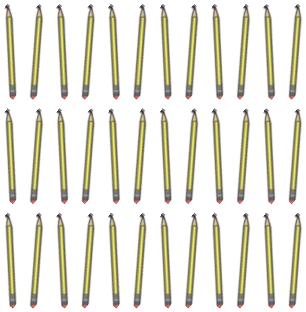

How many lots of 12 are there in 36?

3

Section 7

Maya is 15 years old.

Her sister is 4 years older.

How old is her sister?

19

Section 8

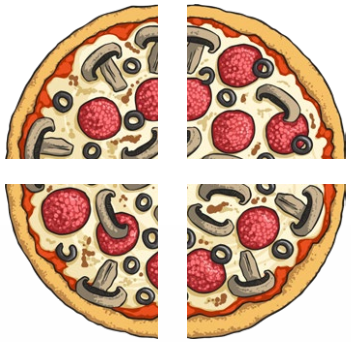

20 tomatoes were shared equally onto each slice.

How many tomatoes were on each slice?

5

twinkl.co.uk