Summer Themed

# Maths Activity Booklet Answers

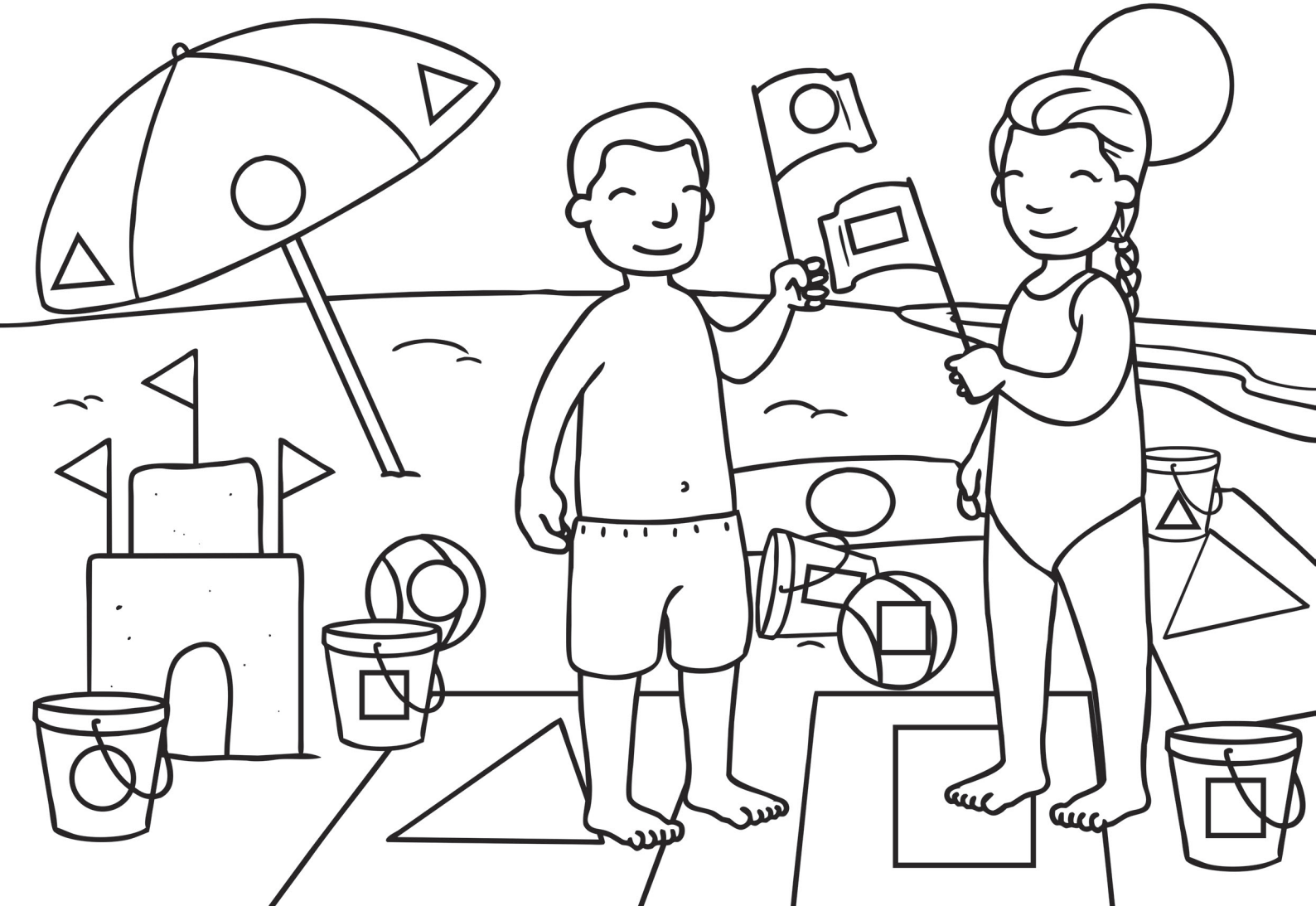

visit twinkl.com

# Addition and Subtraction to 20 Colour by Number **Answers**

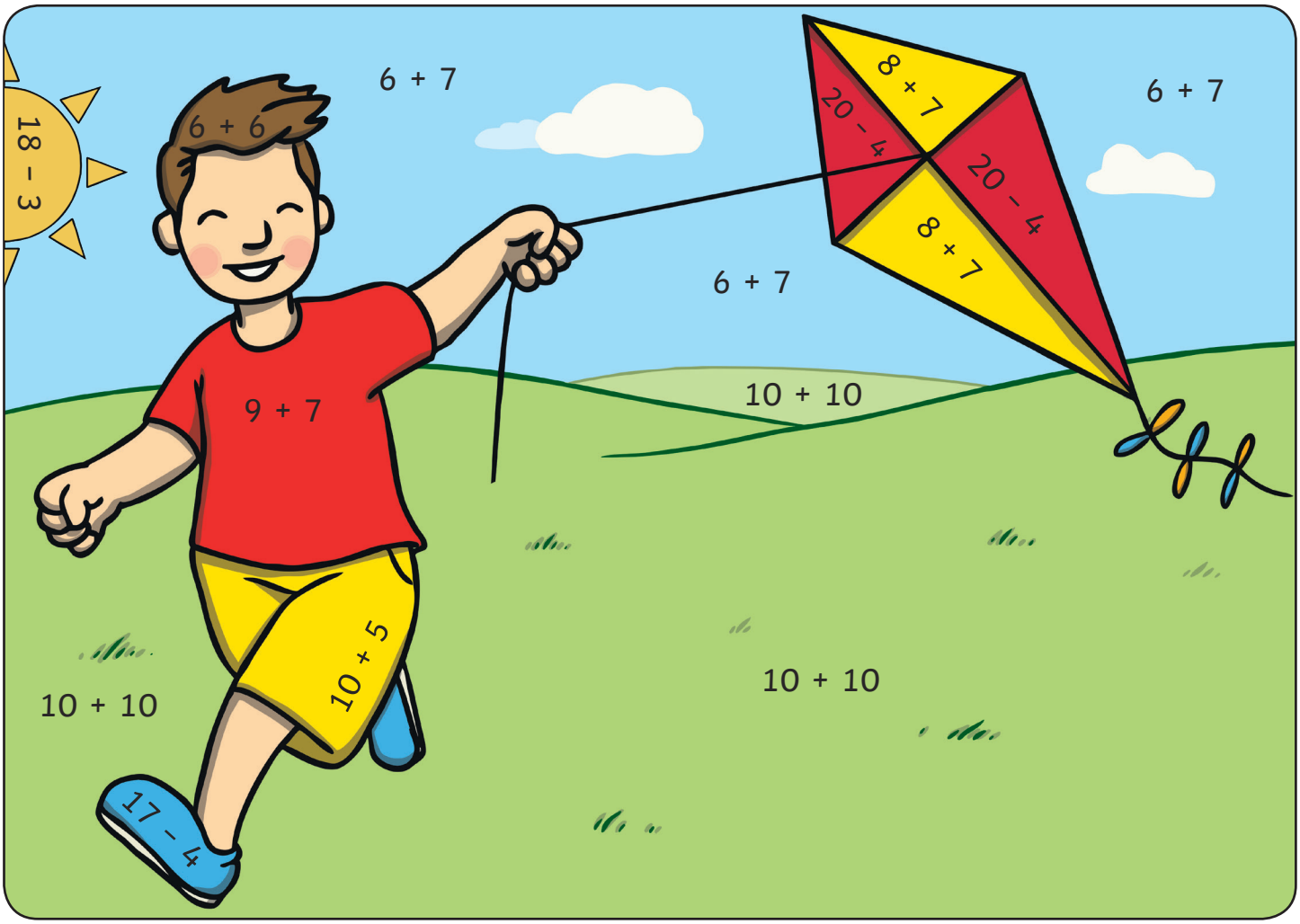


| **Answer:** | **16** | **15** | **20** | **12** | **13** |
|---|---|---|---|---|---|
| **Colour:** | red | yellow | green | brown | blue |



visit twinkl.com

# Addition and Subtraction to 20 Summer Mosaic **Answers**

yellow = 0-8 pink = 9-15 brown = 16-20

| | | | | | | | |
|---|---|---|---|---|---|---|---|
| | | | | | | 17 – 1 | |
| | | | 19 – 4 | 9 + 6 | | 17 + 2 | |
| | | 10 – 1 | 6 + 5 | 19 – 10 | 12 + 2 | 18 – 2 | |
| | 15 – 4 | 12 + 3 | 18 – 9 | 11 + 2 | 17 – 2 | 5 + 8 | |
| | 20 – 20 | 5 + 2 | 17 – 9 | 2 + 6 | 2 – 1 | 2 + 2 | |
| | 9 – 1 | 8 + 0 | 10 – 2 | 1 + 6 | 18 – 10 | 4 + 3 | |
| | | 14 – 7 | 6 – 3 | 3 + 2 | 5 + 2 | | |
| | | | 7 – 4 | 20 – 12 | | | |
| | | | 5 + 1 | 2 + 6 | | | |

**Challenge:** You have 5 ice creams. You eat 2. How many do you have left? Write this problem as a calculation.

**5 – 2 = 3**



visit twinkl.com

# I Spy and Count to 20 **Answers**

| Object | Numeral | Number Word | Object | Numeral | Number Word |
|---|---|---|---|---|---|
| 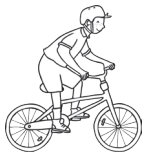 | **10** | **ten** | 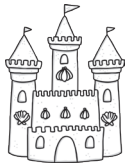 | **1** | **one** |
| 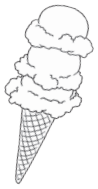 | **2** | **two** | 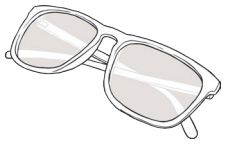 | **9** | **nine** |
| 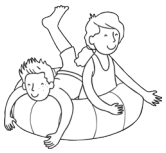 | **3** | **three** | 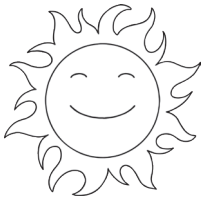 | **11** | **eleven** |
| 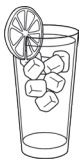 | **10** | **ten** | 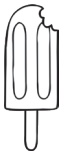 | **15** | **fifteen** |

# 2D Shape Hunt **Answers**

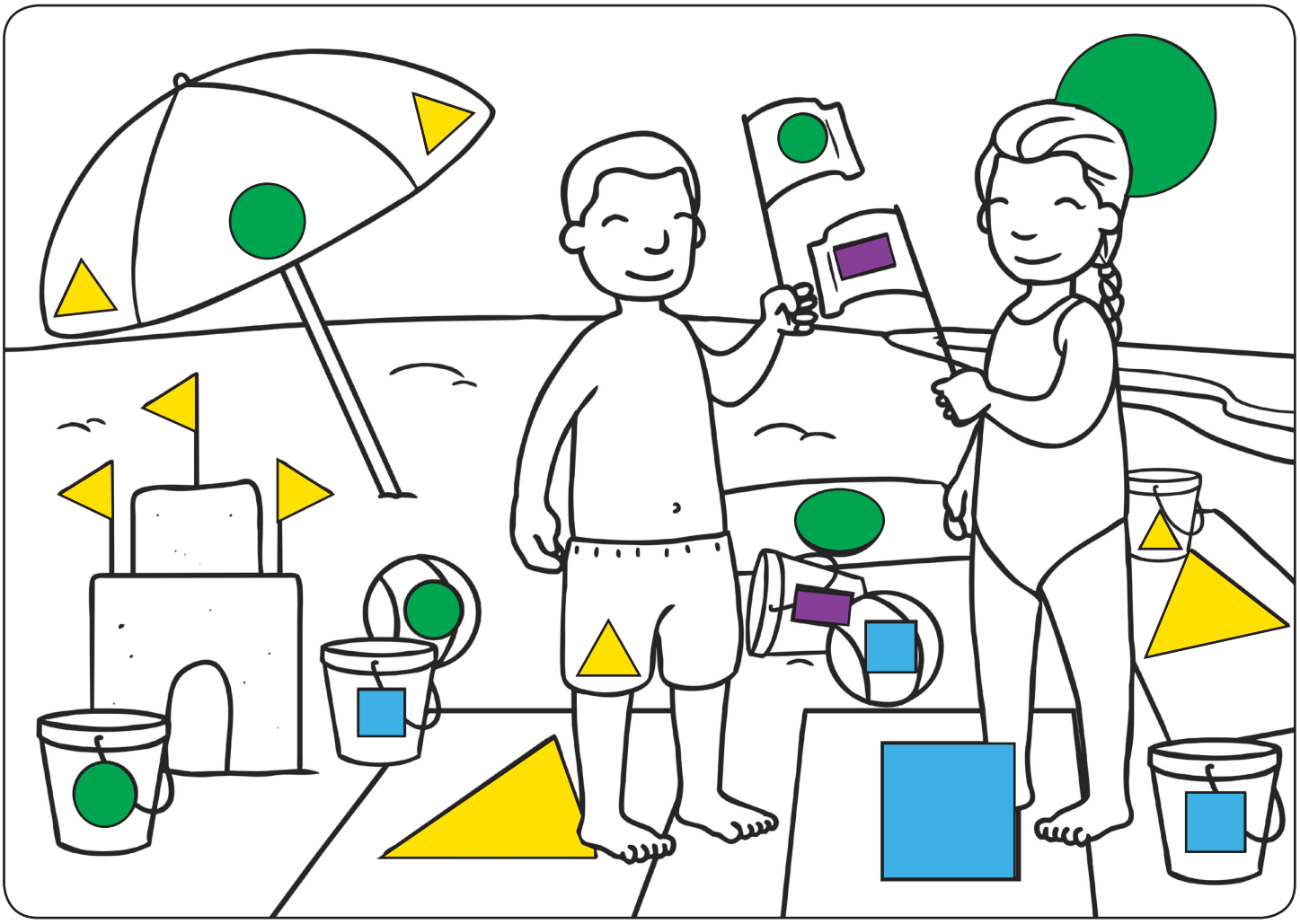

| | | | |
|---|---|---|---|
| | 6 | | 4 |
| | 9 | | 2 |



visit twinkl.com

# Number Representations to 20 Match Up **Answers**

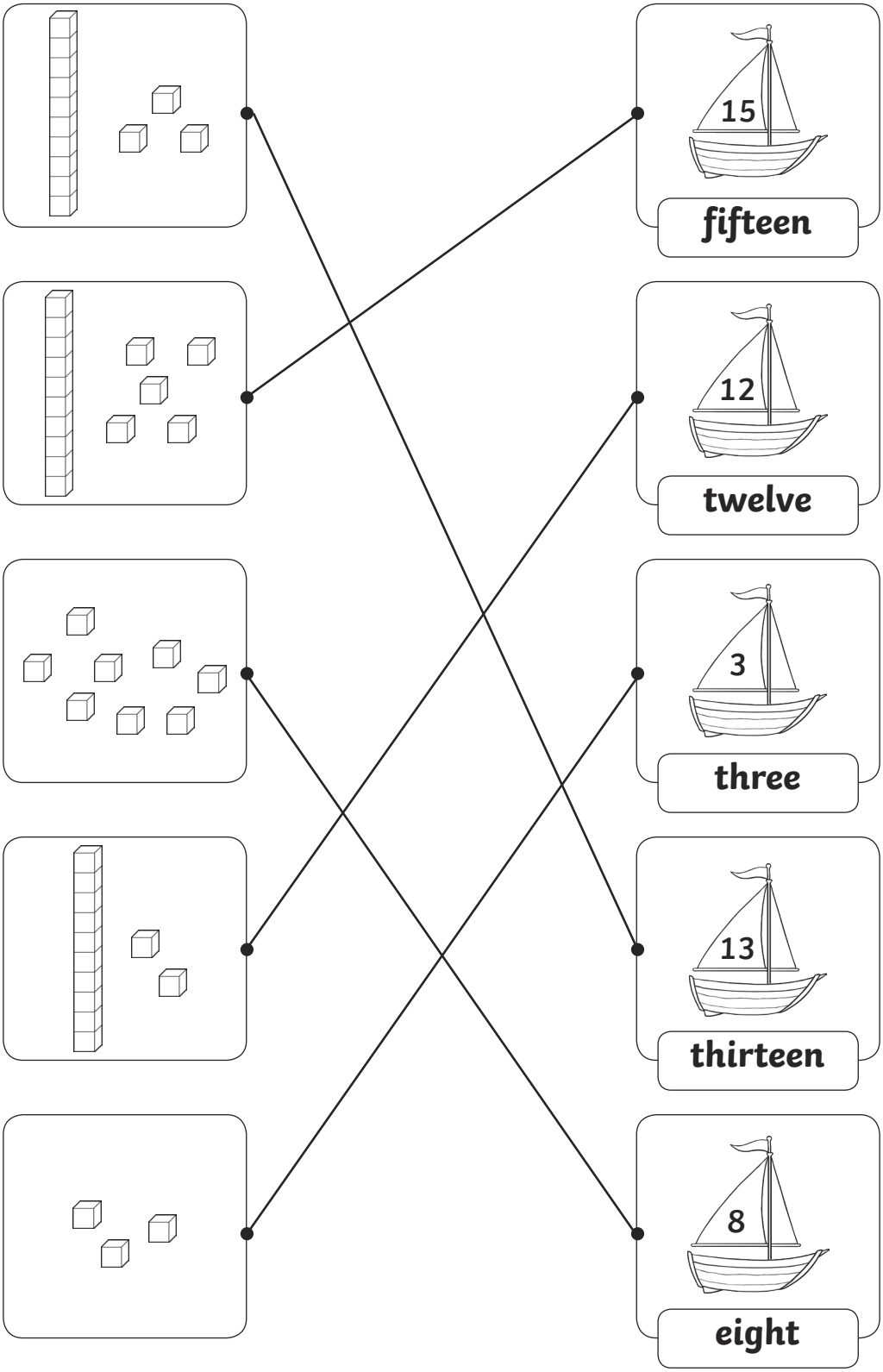




visit twinkl.com

# Summer Fruits Fractions **Answers**

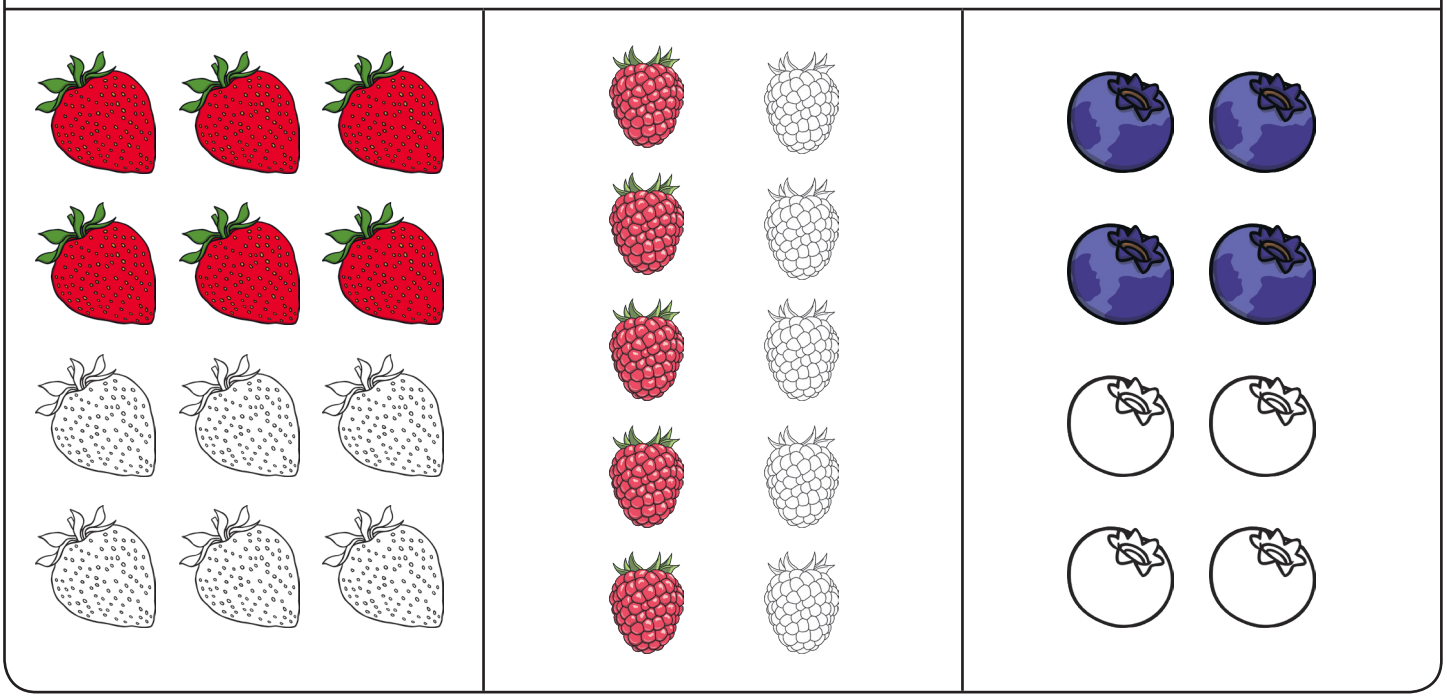

For each group of summer fruits, colour in $\frac{1}{2}$.

Other combinations may be coloured, provided it is the correct amount of fruit.

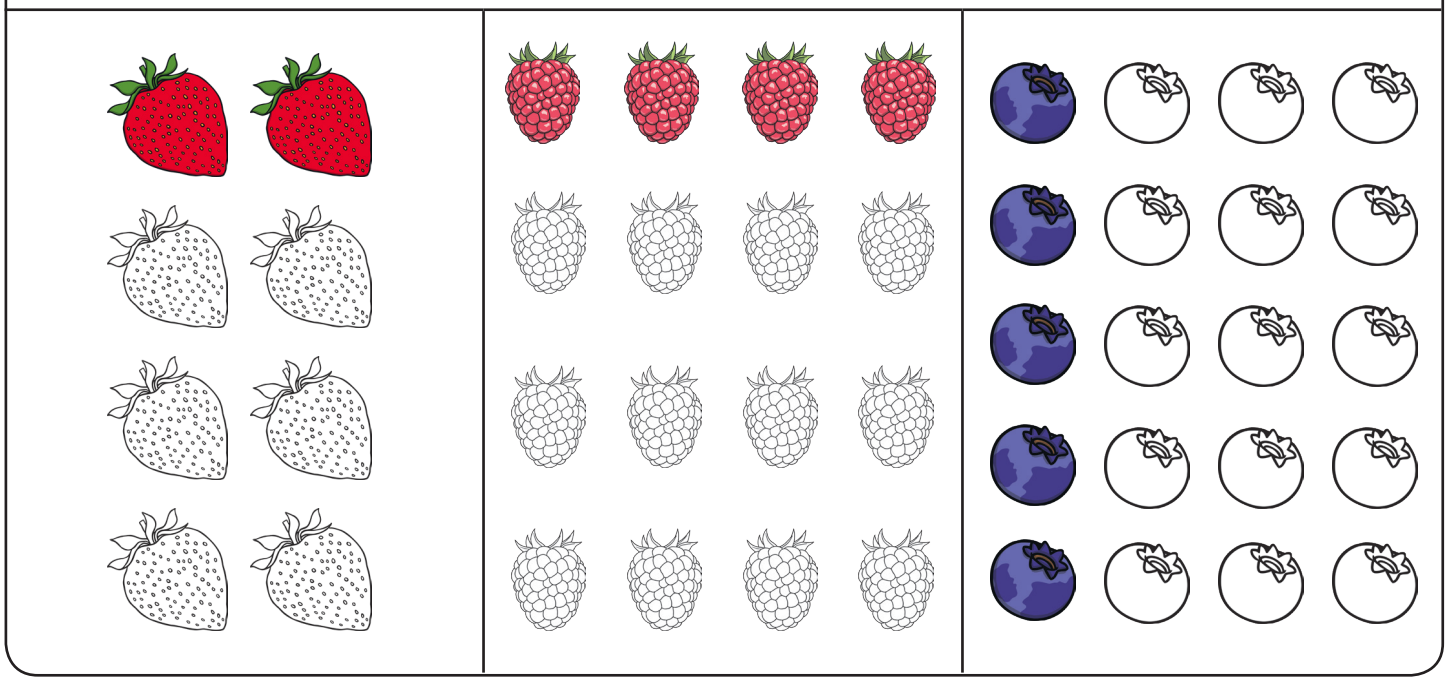

For each group of summer fruits, colour in $\frac{1}{4}$.

Other combinations may be coloured, provided it is the correct amount of fruit.



visit twinkl.com

# Telling the Time **Answers**

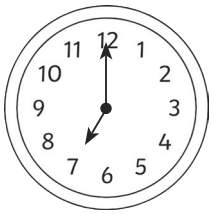
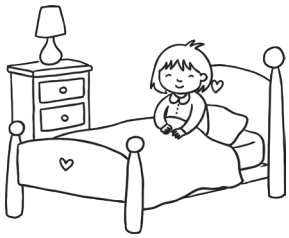

What time do you get up to go on holiday?
**7 o'clock**

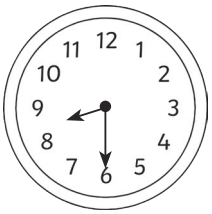
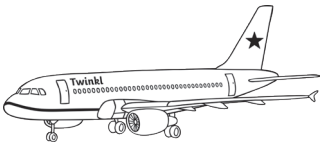

What time do you set off on holiday?
**half past 8**

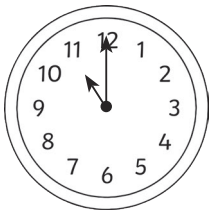
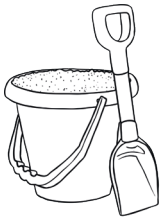

What time do you play on the beach?
**11 o'clock**

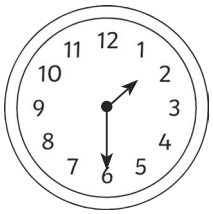
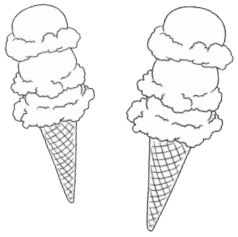

What time do you eat an ice cream?
**half past 1**

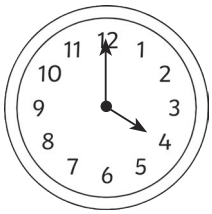
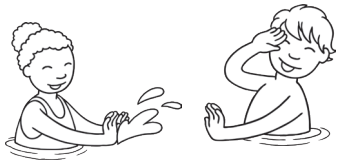

At 4 o'clock, you go swimming. Draw the hands on the clock.

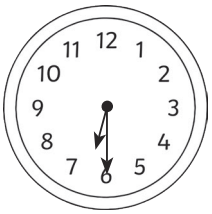
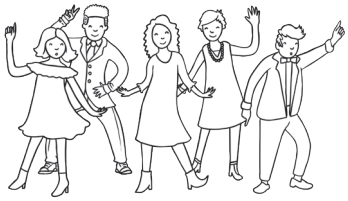

At half past 6, you go to a disco. Draw the hands on the clock.

If you go on holiday the day after Sunday, what day will you go on holiday?
**Monday**

If you go to the beach on the second day of your holiday, what day will you go to the beach?
**Tuesday**


visit twinkl.com

# Counting in 2s Maze **Answers**

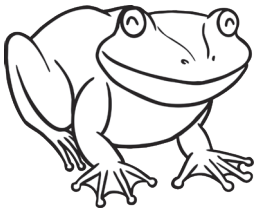

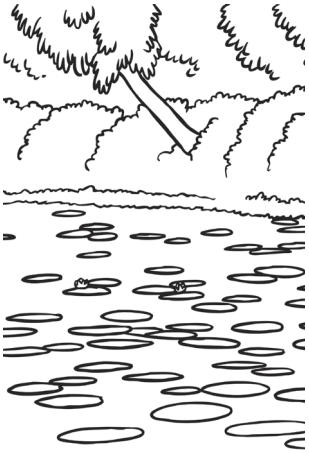

| | | | | | | | | |
|---|---|---|---|---|---|---|---|---|
| | | **0** | **2** | **4** | **6** | **8** | 2 | 8 |
| | | 10 | | 8 | | **10** | | 12 |
| | | 2 | 14 | **16** | **14** | **12** | 46 | 4 |
| | | 12 | | **18** | | 16 | | 34 |
| 10 | 8 | 4 | 44 | **20** | **22** | **24** | 32 | 6 |
| 2 | | 22 | | 30 | | **26** | | 36 |
| 6 | 4 | **36** | **34** | **32** | **30** | **28** | 14 | 2 |
| 20 | | **38** | | 28 | | 8 | | |
| 2 | 26 | **40** | 32 | 30 | 28 | 2 | | |
| 24 | | **42** | | 46 | | **54** | | |
| 2 | 6 | **44** | **46** | **48** | **50** | **52** | | |

visit twinkl.com

# Picnic Time Multiplication **Answers**

1.

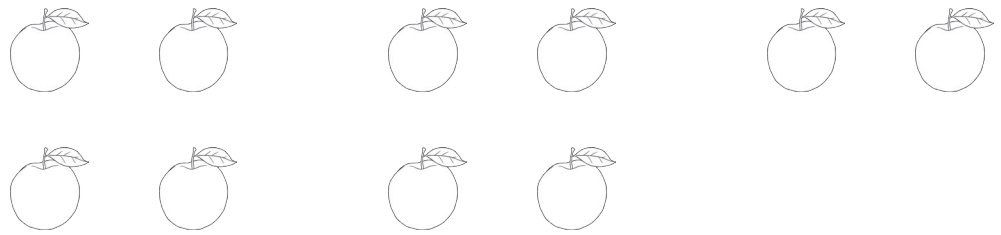

5 children are on a picnic. Each child eats 2 apples. How many apples are eaten?

| Answer: | **10** |
|---|---|

2.

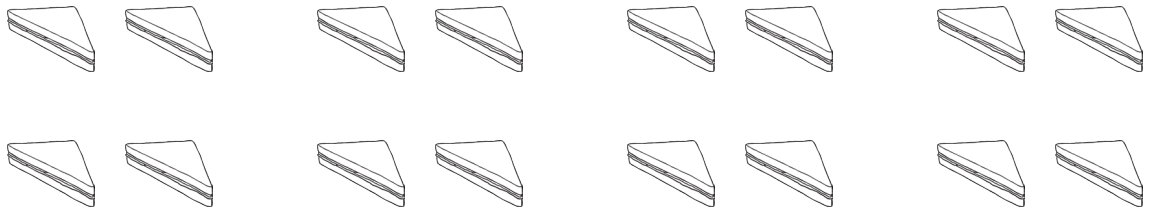

8 children are on a picnic. Each child eats 2 sandwiches. How many sandwiches are eaten?

| Answer: | **16** |
|---|---|

3.

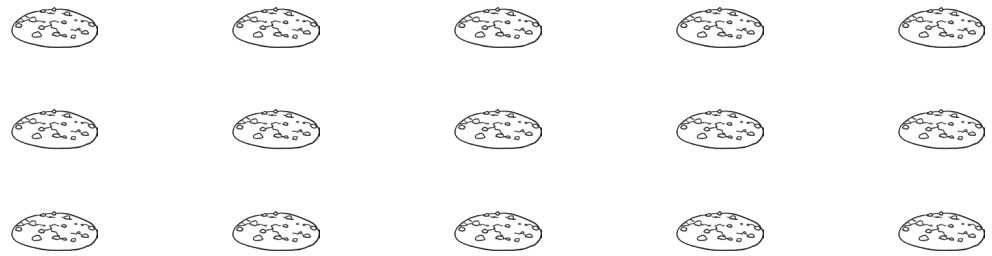

3 children are on a picnic. Each child eats 5 biscuits. How many biscuits are eaten?

| Answer: | **15** |
|---|---|



visit twinkl.com