What Is Halving?

Halving Shapes

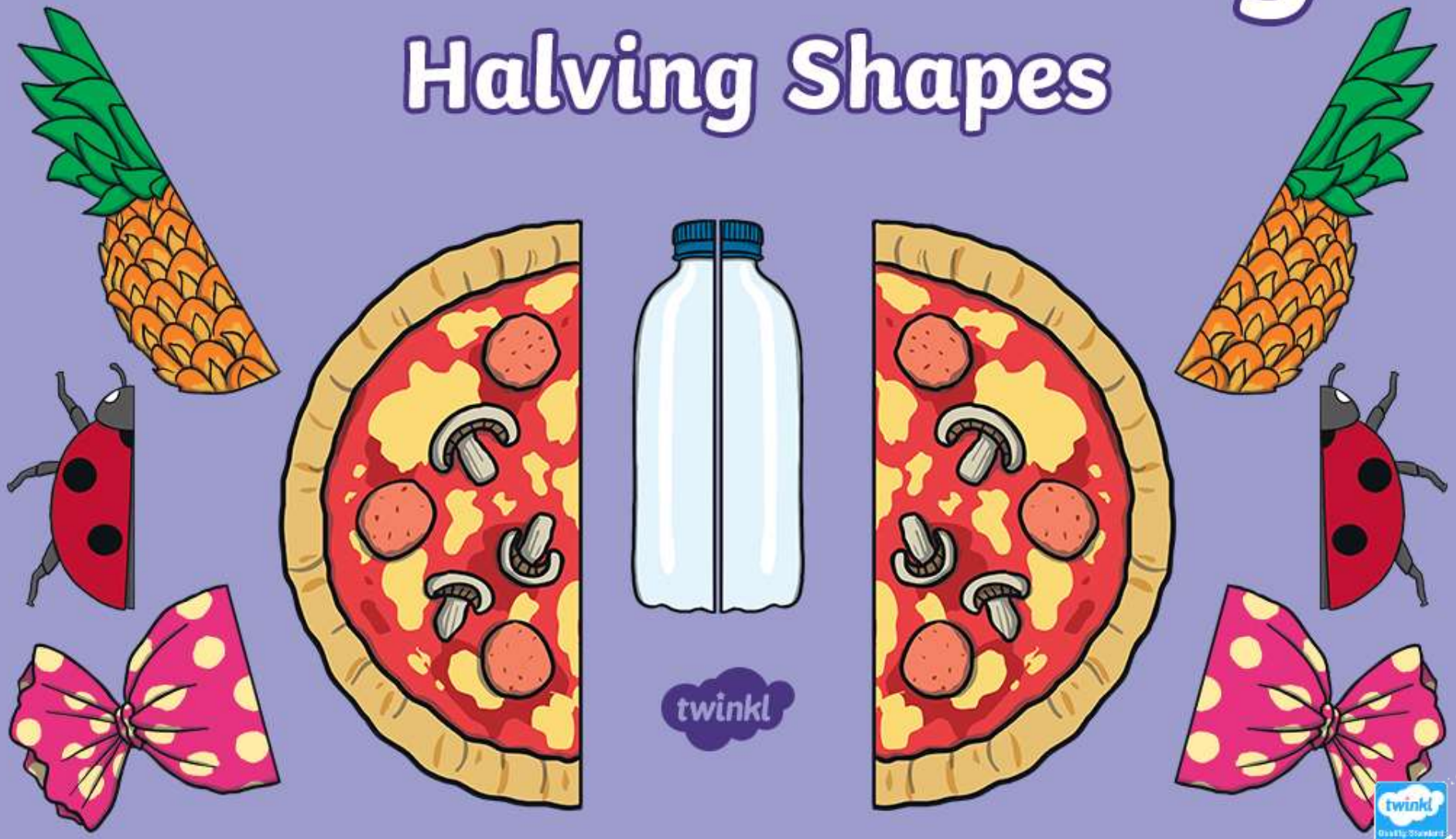

What Is Halving?

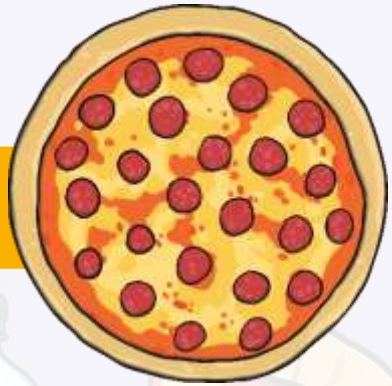

This is the **whole** pizza.

The pizza has been cut into 2 **halves**.
Each piece is the same size.

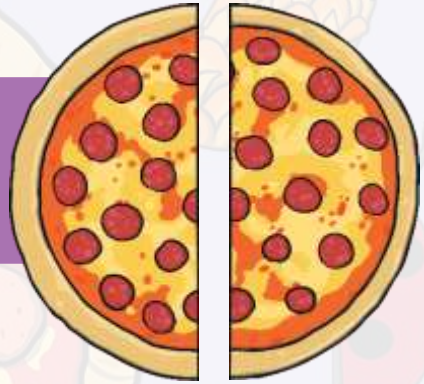

This is one **half** of the pizza.

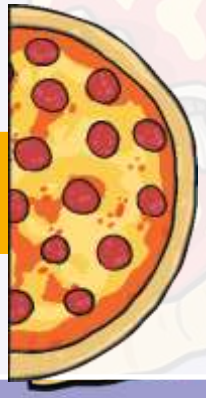

twinkl.com

Making Halves

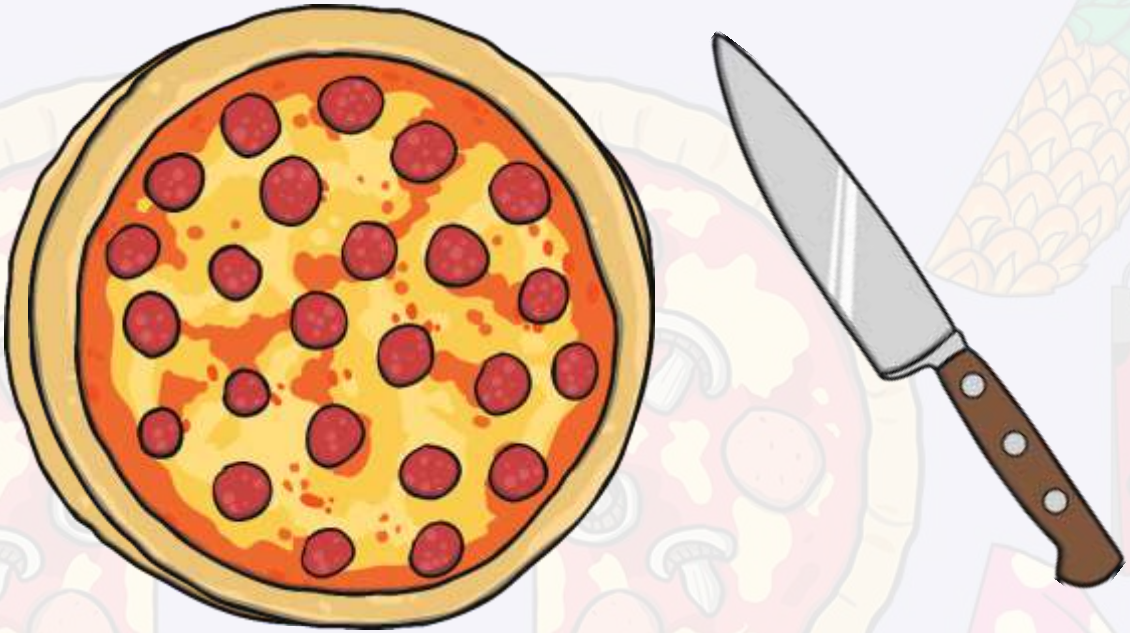

This is a **whole** pizza.
Can you click on the knife to cut it into two **halves**?

You have made two **halves**. Each piece is a **half**.

twinkl.com

Finding Halves

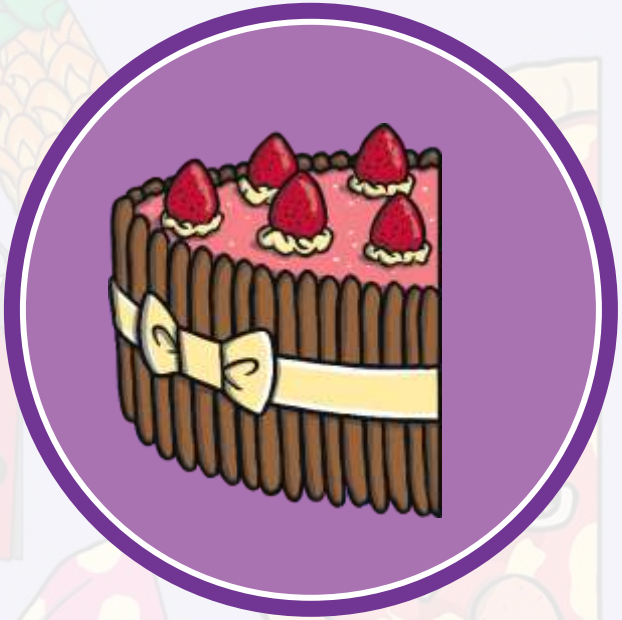

Half of this cake is missing. Can you find the other **half**?

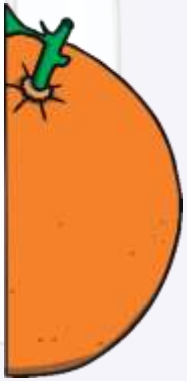

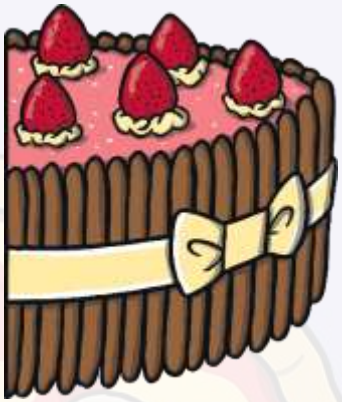

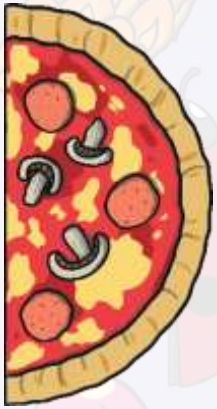

The two **halves** make a **whole**.

twinkl.com

Finding Halves

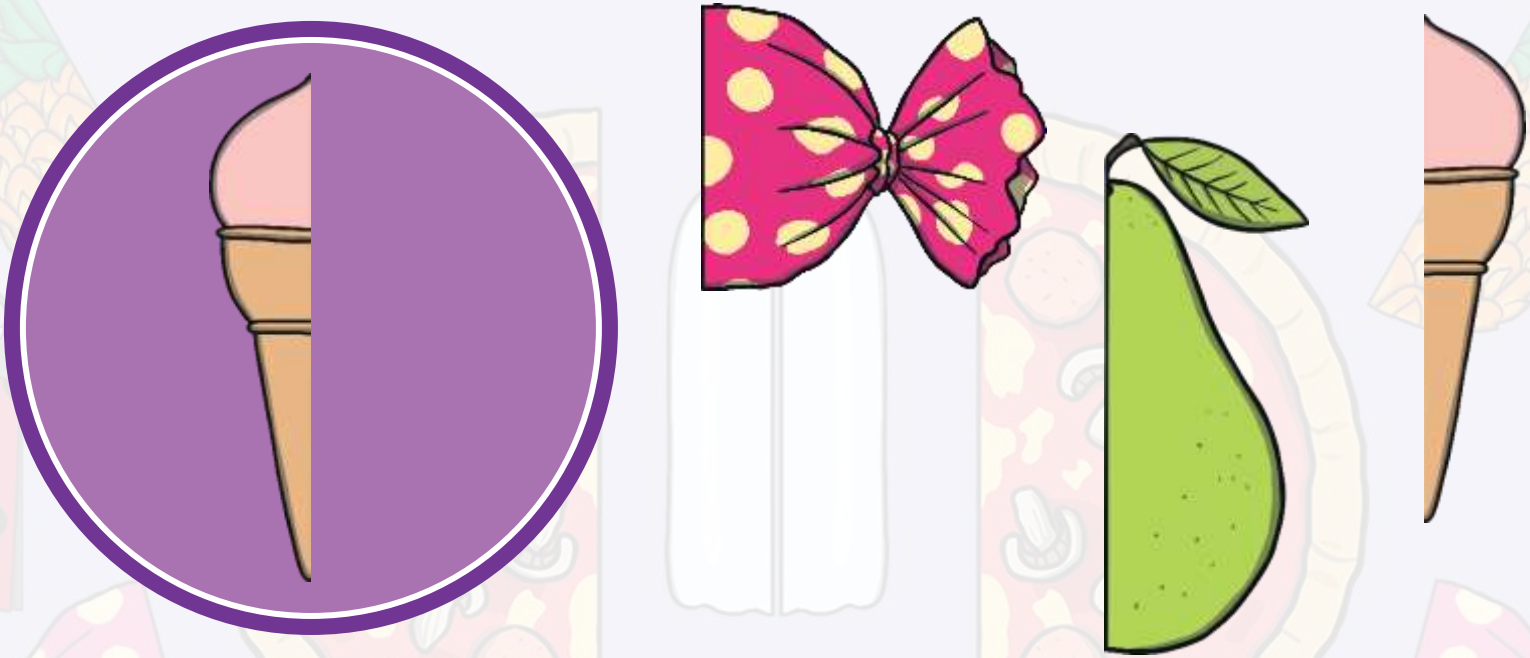

Half of this ice cream is missing. Can you find the other **half**?

Each **half** is the same size.

twinkl.com

Finding Halves

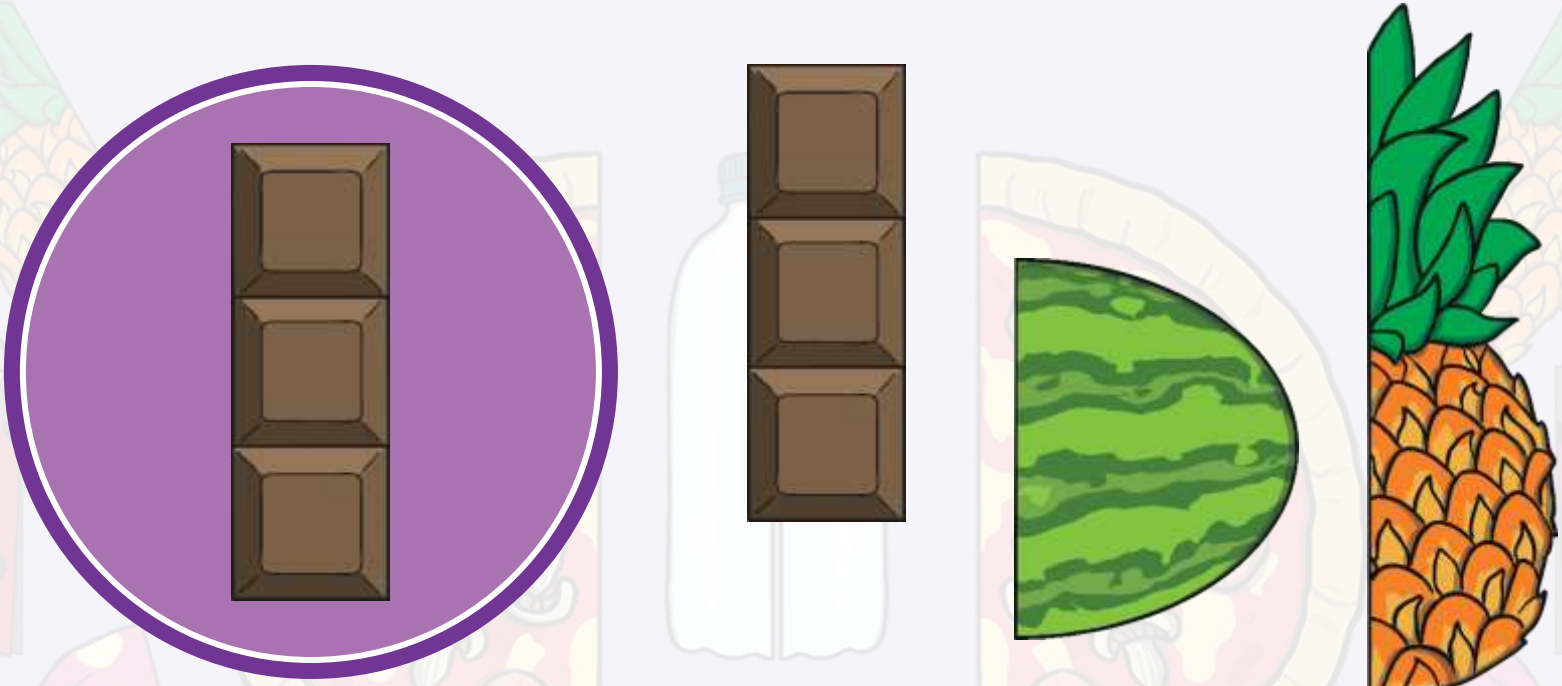

Half of this chocolate is missing. Can you find the other **half**?

The two **halves** of chocolate are equal.

twinkl.com

Finding Halves

Half of this melon is missing. Can you find the other **half**?

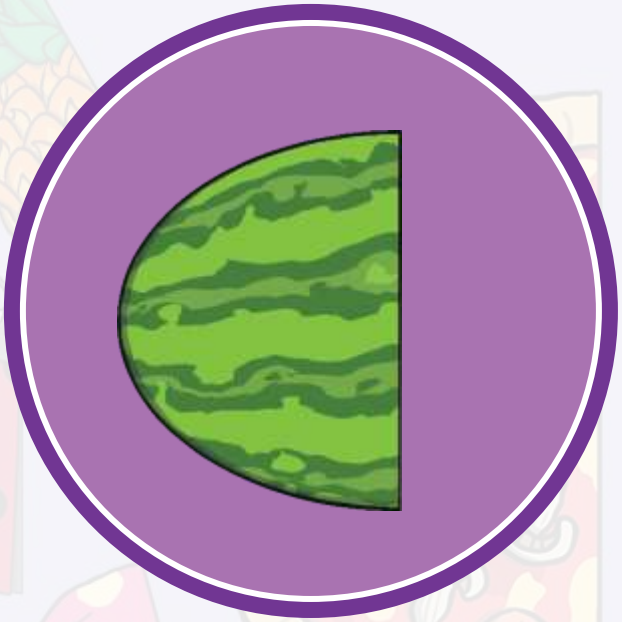

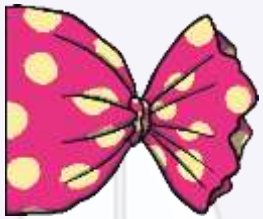

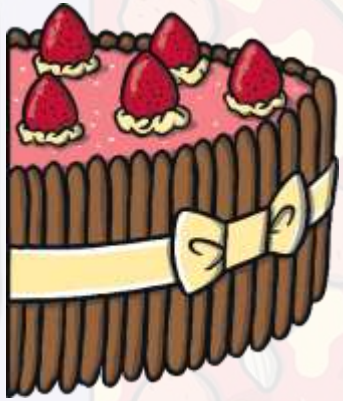

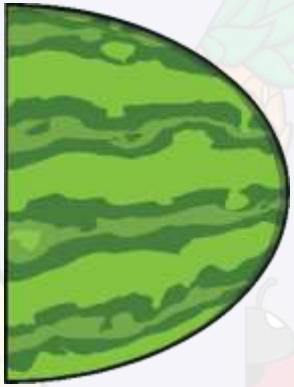

How many people can share the melon when it is in **halves**?

twinkl.com

Finding Halves

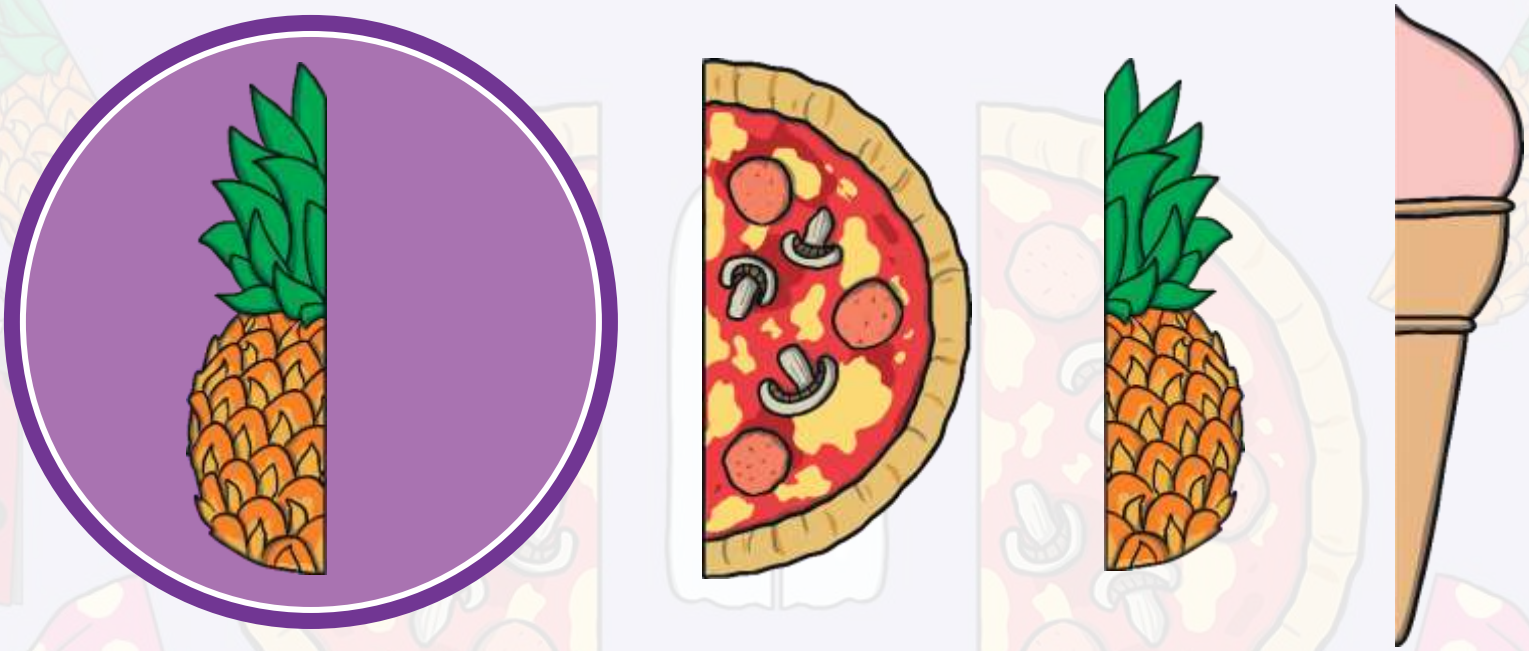

Half of this pineapple is missing. Can you find the other **half**?

This is the **whole** pineapple.

twinkl.com

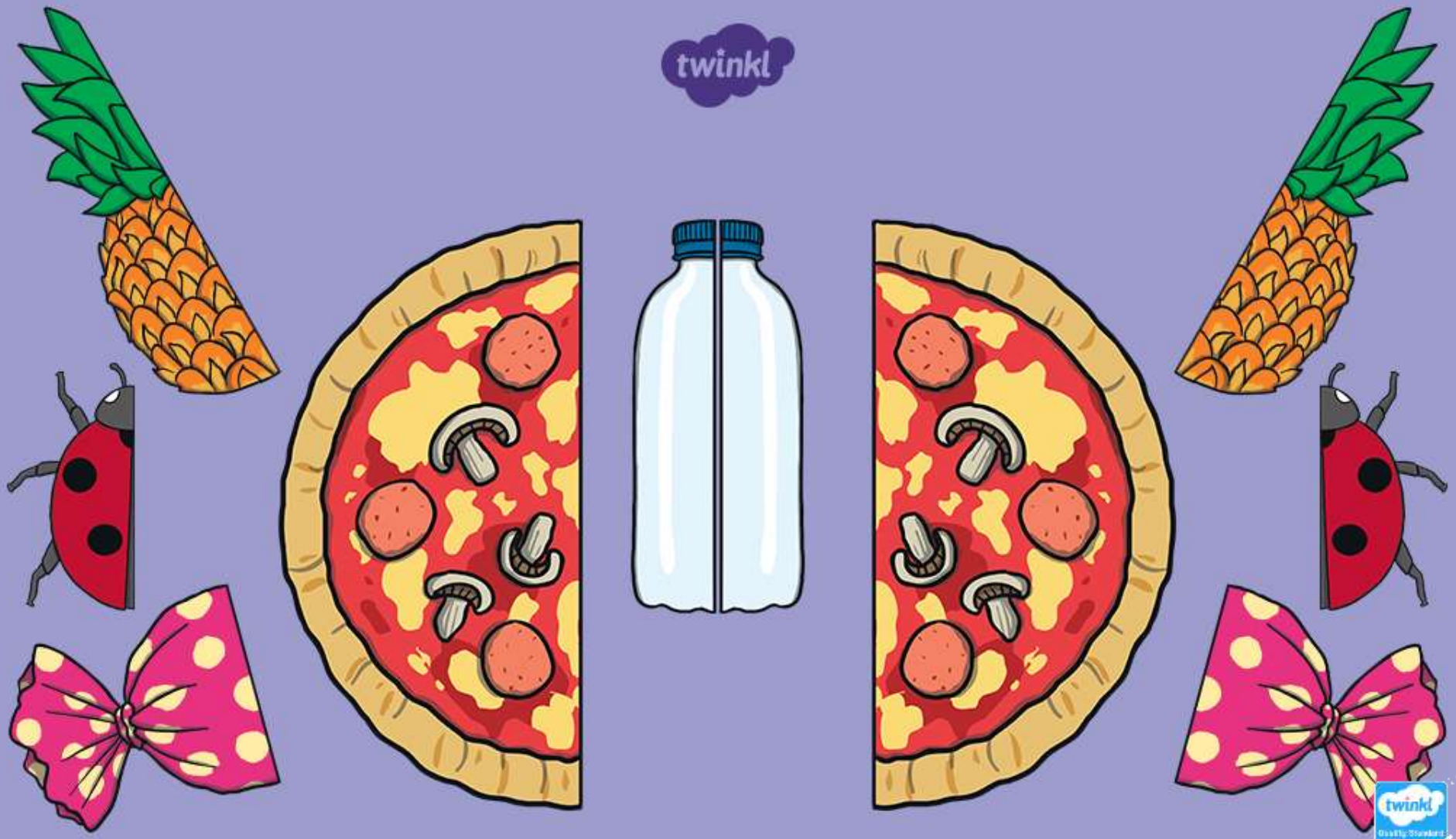