Maths Activity Mat

①

Section 1

Put in the missing numbers.

12		14		16		18		20

Section 2

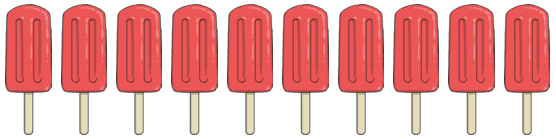

Add 2 more lollies.

There would be ☐ lollies altogether.

Section 3

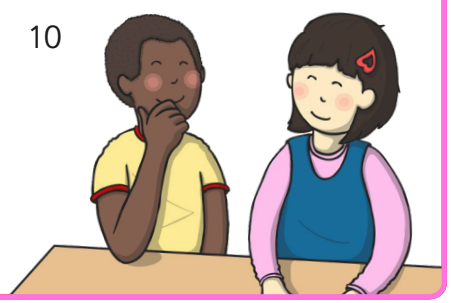

What's the missing number?

12 - ☐ = 10

Section 4

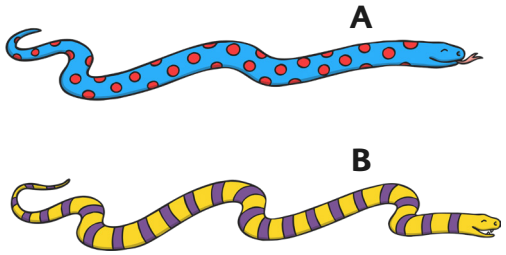

Which snake is the shortest?

☐

Section 5

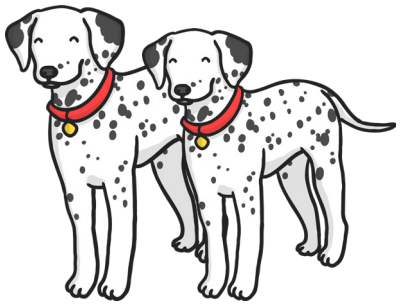

Two dogs eat 5 biscuits each. How many biscuits did they eat altogether?

☐

Section 6

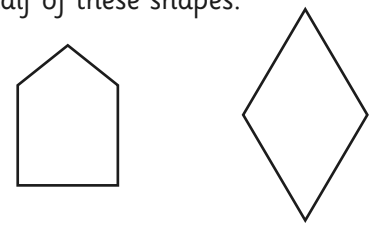

Colour half of these shapes.

Section 7

Circle the even numbers.

12 16 7 13 8

Section 8

16 + ☐ = 20

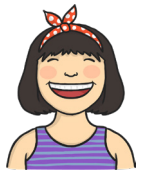

11 + ☐ = 20

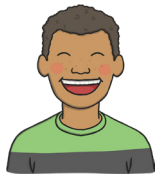

twinkl.co.uk

Maths Activity Mat: 1

Answers

Section 1

Put in the missing numbers.

12	**13**	14	**15**	16	**17**	18	**19**	20

Section 2

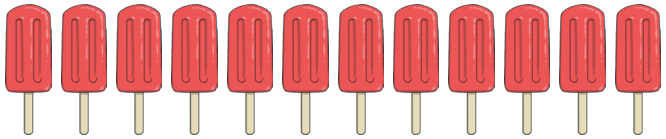

Add 2 more lollies.

There would be **12** lollies altogether.

Section 3

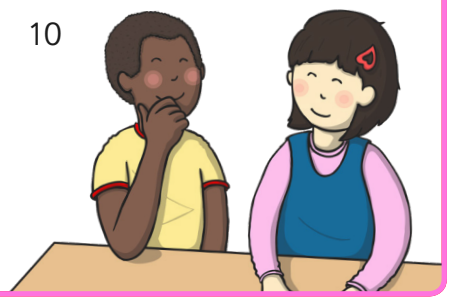

What's the missing number?

12 - **2** = 10

Section 4

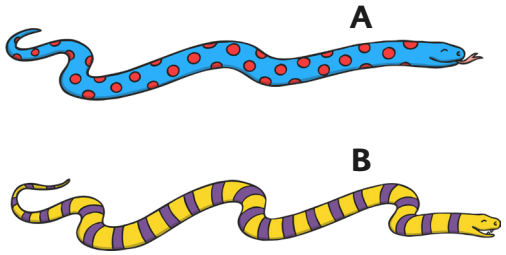

Which snake is the shortest?

A

Section 5

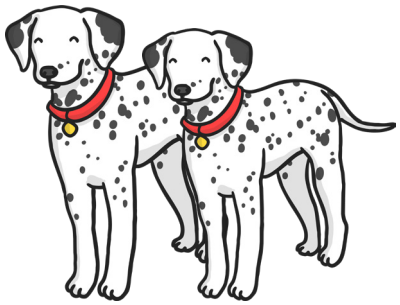

Two dogs eat 5 biscuits each. How many biscuits did they eat altogether?

10

Section 6

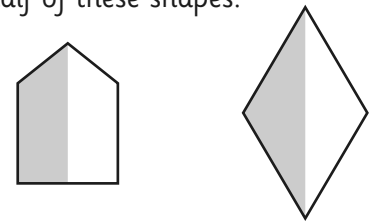

Colour half of these shapes.

Section 7

Circle the even numbers.

12 7 16 13 8

Section 8

16 + **4** = 20

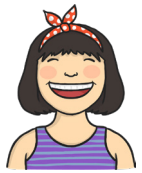

11 + **9** = 20

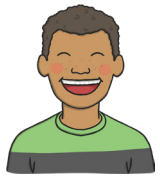

twinkl.co.uk