Maths Activity Mat

④

Section 1

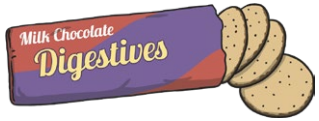

There are 20 biscuits in a packet.

Grace eats 5.

Sara eats 6.

How many are left in the packet?

Section 2

Match the numbers with their names:

12	sixteen
15	eight
8	twelve
16	fifteen

Section 5

Draw the coins you need to make 14p.

Section 6

Choose the correct symbol to complete the number sentence.

- × +

2 ☐ 5 = 7

8 ☐ 4 = 4

Section 3

Which would weigh more? Circle the heaviest.

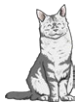 or 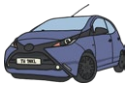

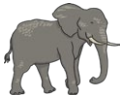 or 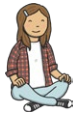

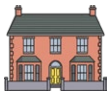 or 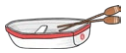

Section 4

20 → 10 less → ☐

50 → 10 less → ☐

80 → 10 less → ☐

30 → 10 less → ☐

Section 7

Draw a picture to show this:
1 + 9 = 10

Section 8

It's Mickey's birthday tomorrow. Today is Saturday. What day is Mickey's birthday?

twinkl.co.uk

Maths Activity Mat: 4

Answers

Section 1

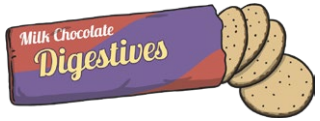

There are 20 biscuits in a packet.

Grace eats 5.

Sara eats 6.

How many are left in the packet?

9

Section 2

Match the numbers with their names:

12 — twelve

15 — fifteen

8 — eight

16 — sixteen

Section 5

Draw the coins you need to make 14p.

Accept any combination of coins that totals 14p.

For example:

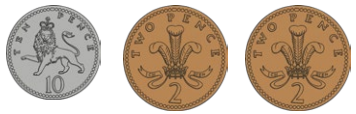

Section 6

Choose the correct symbol to complete the number sentence.

- × +

2 [**+**] 5 = 7

8 [**-**] 4 = 4

Section 3

Which would weigh more? Circle the heaviest.

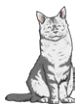

or

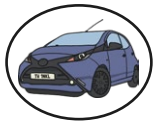

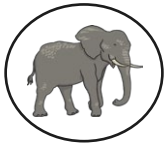

or

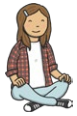

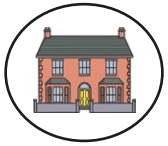

or

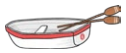

Section 4

20 →	10 less	→	**10**
50 →	10 less	→	**40**
80 →	10 less	→	**70**
30 →	10 less	→	**20**

Section 7

Draw a picture to show this:
1 + 9 = 10

Any picture that shows the calculation, such as:

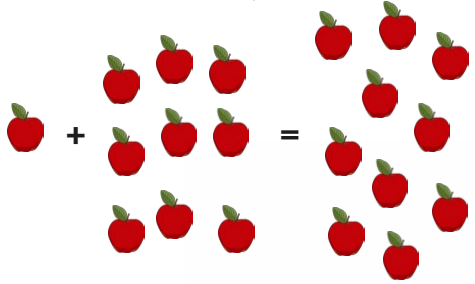

Section 8

It's Mickey's birthday tomorrow. Today is Saturday. What day is Mickey's birthday?

Sunday

twinkl.co.uk