Doubling Donuts Activity

Use a mirror to reflect the plate. How many donuts can you see on the whole plate? Complete the number sentence to show the doubles.

Double 3 is ☐

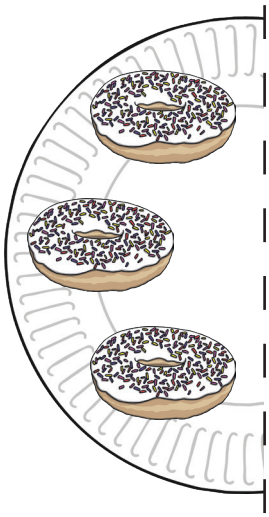

Double 4 is ☐

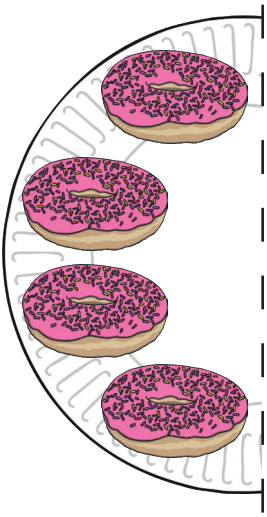

Double 1 is ☐

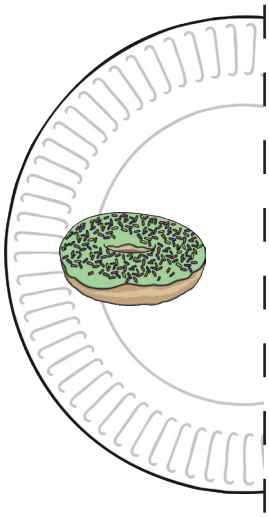

Double 2 is ☐

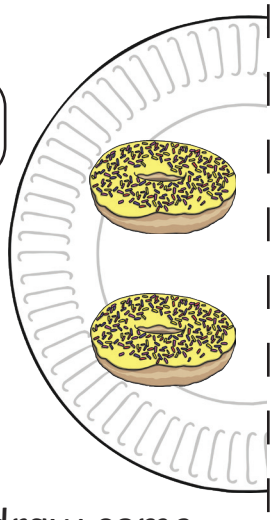

Challenge: Can you draw some donuts on the plate? What is double your number?

Double ☐ is ☐

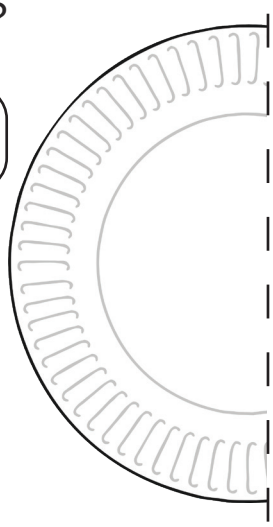

Double 5 is ☐

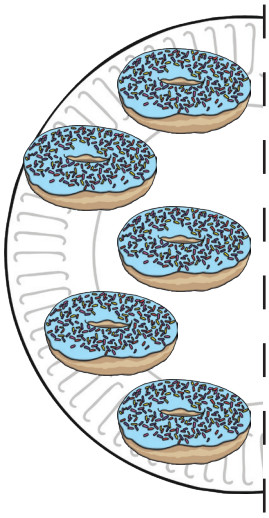