Treasures in the Garden

Addition and Subtraction

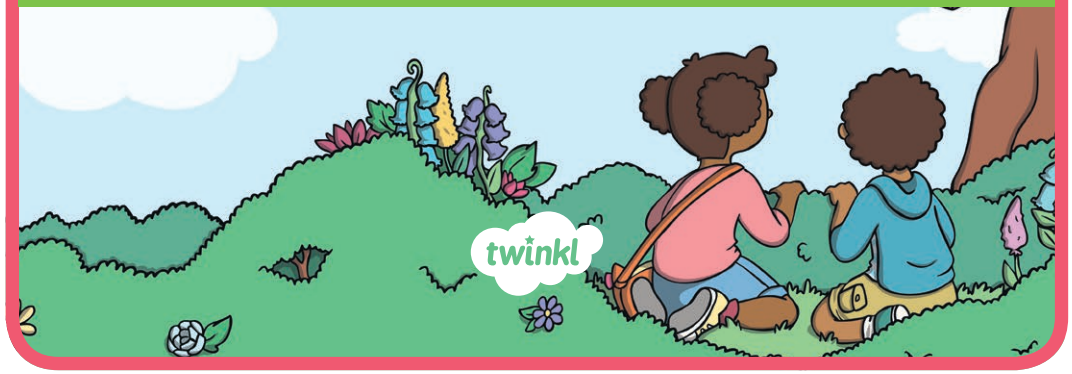

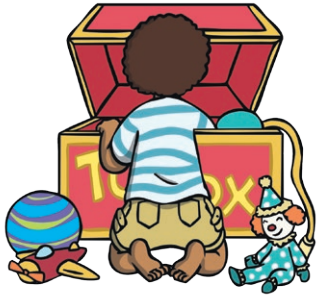

Jake tips out all his toys as he tries to find his favourite teddy. He pulls 13 toys out of his toy box and 7 toys from under his bed. How many toys does he have altogether?

1

twinkl.com

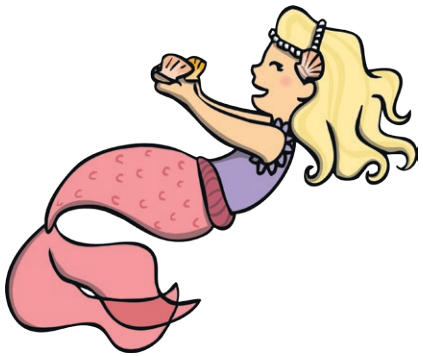

The mermaids give Holly and Jake some shells. 18 shells are blue and 5 shells are silver. How many shells do they have altogether?

2

twinkl.com

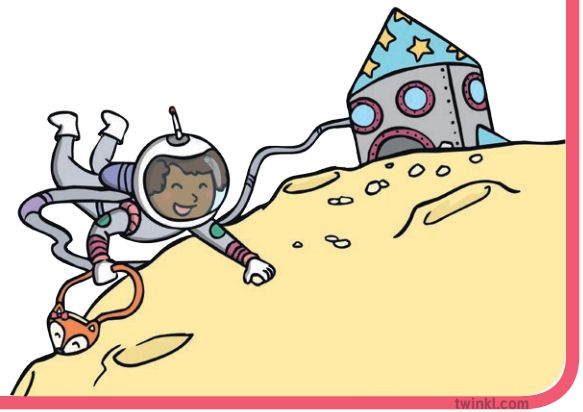

Holly and Jake divide the space rocks between them. Holly carries 19 rocks and Jake carries 9 rocks. How many rocks do they have altogether?

3

twinkl.com

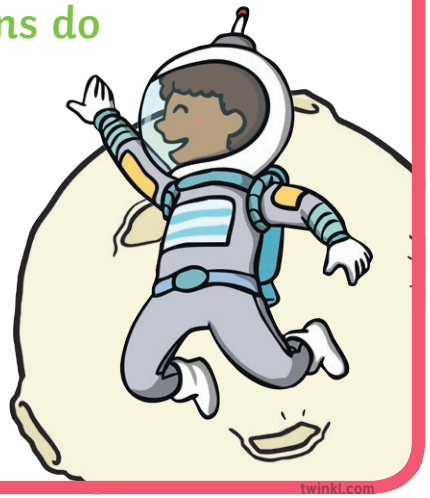

Treasures in the Garden Addition and Subtraction ★

When on their rocket, Jake and Holly saw 7 aliens on planet Blig and 19 aliens on planet Himp. **How many aliens do they see altogether?**

4

twinkl.com

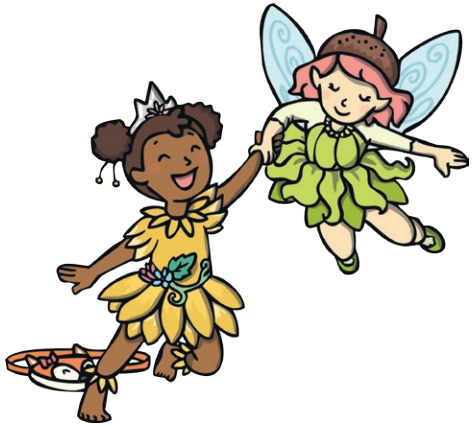

Treasures in the Garden Addition and Subtraction ★★

Jake's crown had 25 jewels. Holly's crown had 14 fewer jewels. **How many jewels were on Holly's crown?**

1

twinkl.com

Treasures in the Garden Addition and Subtraction ★★

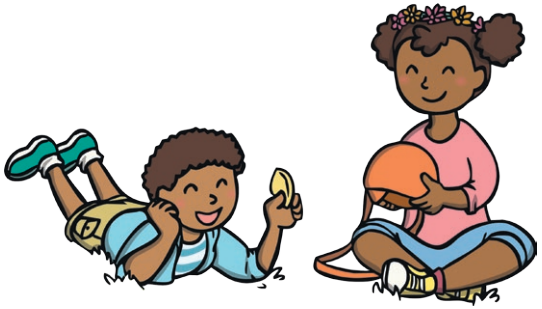

When they checked their bag at the end of their journey, Holly and Jake had collected 30 items, not including the shells. With the shells, they had 45 items altogether. **How many shells did they have?**

2

twinkl.com

Treasures in the Garden Addition and Subtraction ★★

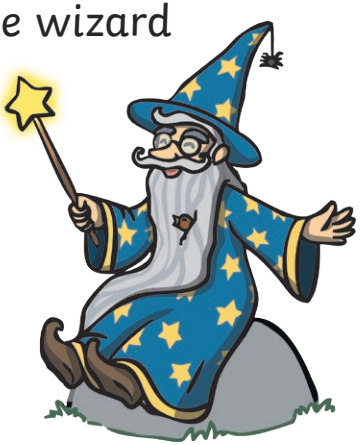

The wizard, Jake and Holly use their wands to grow flowers. Jake grows 8 red flowers, Holly grows 5 purple flowers and the wizard grows 6 yellow flowers. **How many flowers are there altogether?**

3

twinkl.com

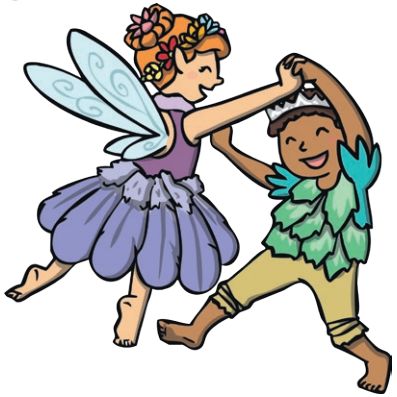

Holly and Jake spent 15 minutes talking to the fairy queen and then 12 minutes dancing with the fairies. How long did they stay with the fairies for?

1

twinkl.com

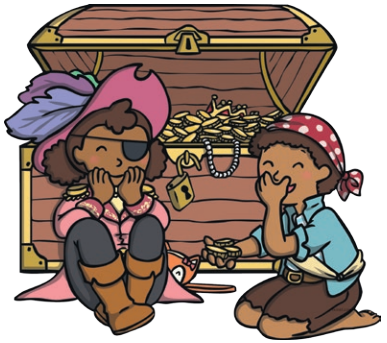

Holly and Jake grab 42 gold coins from the pirates but drop 14 coins as they escape. How many coins do they have left?

2

twinkl.com

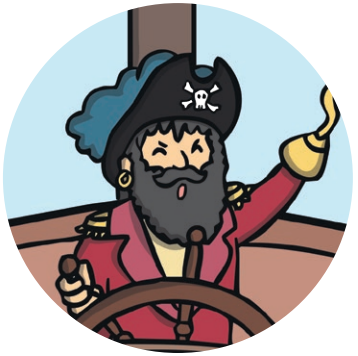

There are 32 pirates on the ship. Some have beards; others do not. If 24 pirates have beards, how many do not have beards?

3

twinkl.com

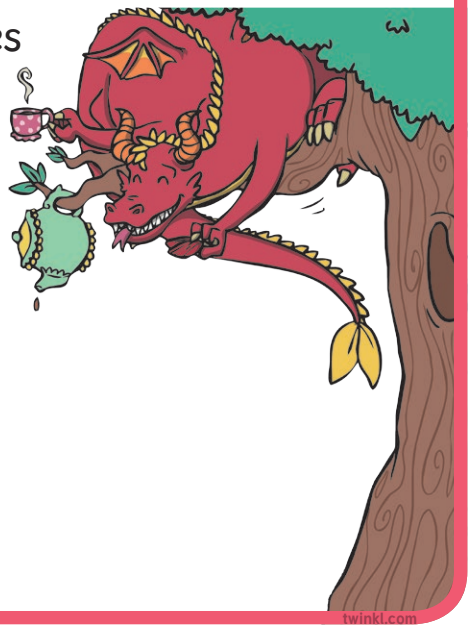

The dragon baked 20 scones for afternoon tea. Holly ate 5, Jake ate 5 and the dragon ate 9. How many were left?

4

twinkl.com

Treasures in the Garden Addition and Subtraction ★★★

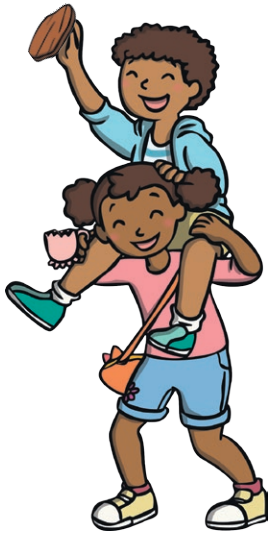

The dragon gave Holly and Jake 23 beautiful scales. 17 of the scales were cracked! How many were not cracked?

5

twinkl.com

Treasures in the Garden Addition and Subtraction Answers

★

1. 10 + 7 = **20 toys**
2. 18 + 5 = **23 shells**
3. 19 + 9 = **28 rocks**
4. 7 + 19 = **26 aliens**

★★

1. 25 – 14 = **11 jewels**
2. 45 – 30 = **15 shells**
3. 8 + 5 + 6 = **19 flowers**

★★★

1. 15 + 12 = **27 minutes**
2. 42 – 14 = **28 coins**
3. 32 – 24 = **8 pirates**
4. 20 – 5 – 5 – 9 = **1 scone**
5. 23 – 17 = **6 scales**

twinkl.com