Q1.

Alfie has some rectangles.

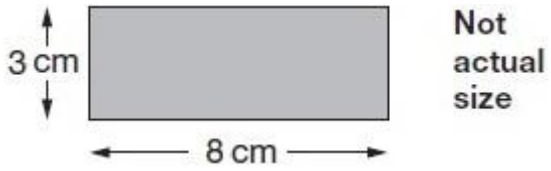

He makes this shape using three of the rectangles.

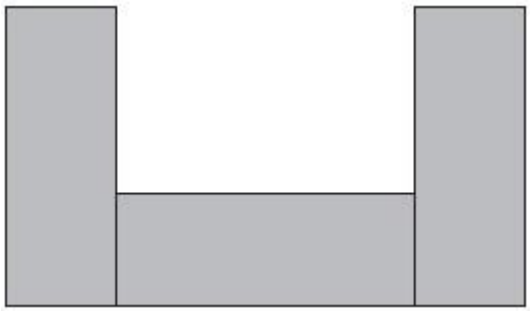

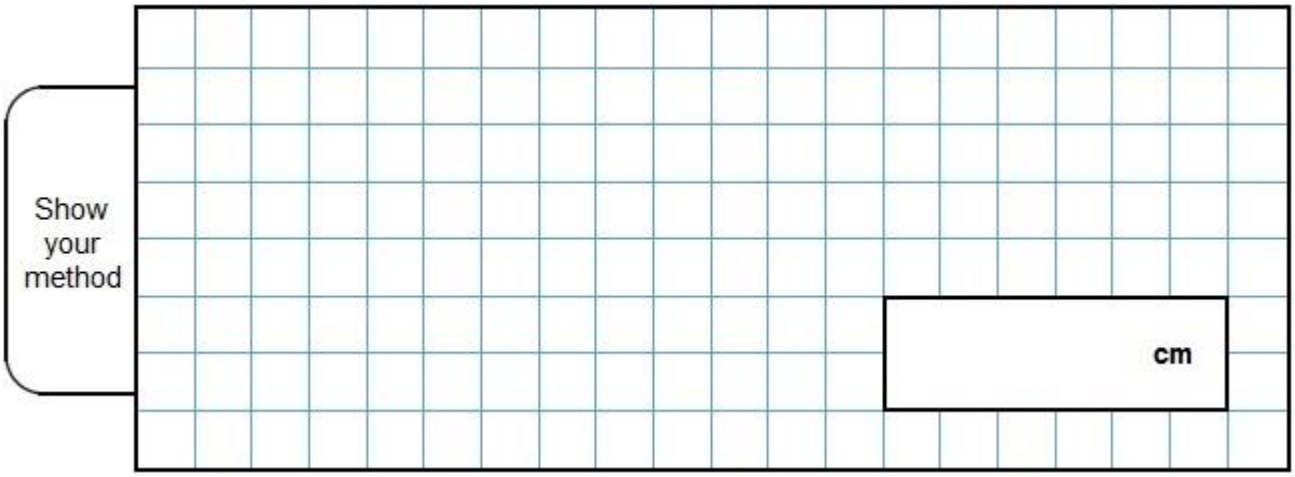

What is the **perimeter** of Alfie's shape?

2 marks

Q2.

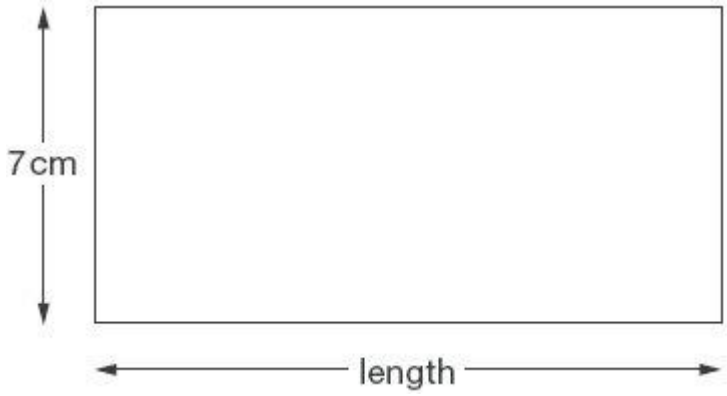

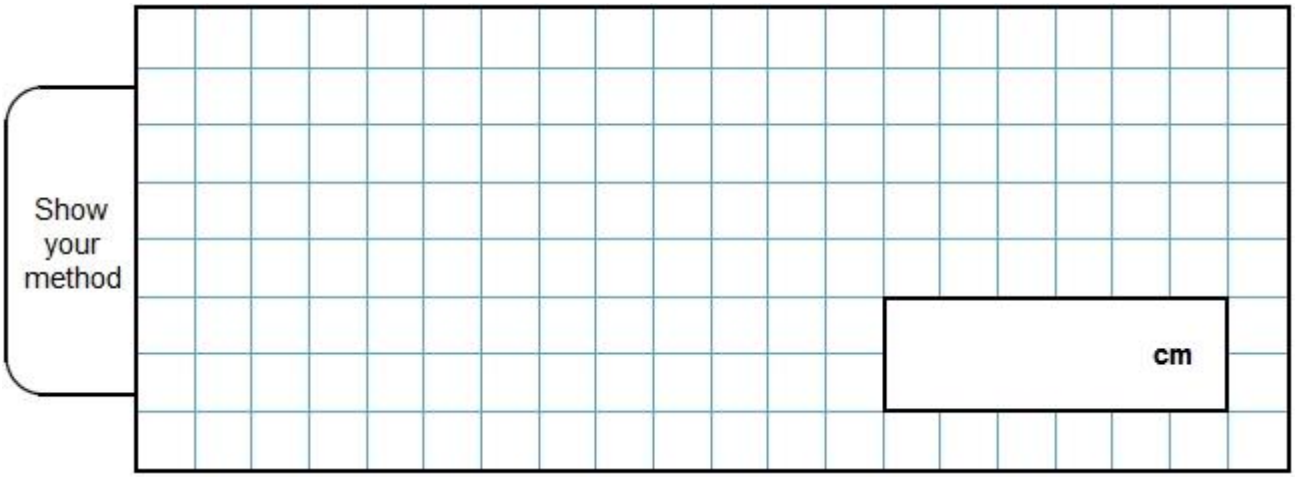

Not actual size

The perimeter of this rectangle is 50 centimetres.

Calculate the length of the rectangle.

2 marks