Fractions and equivalent decimals

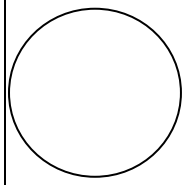	One Whole	$\frac{1}{1}$	1
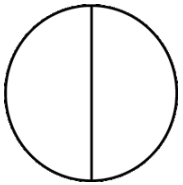	Half	$\frac{1}{2}$	0.5
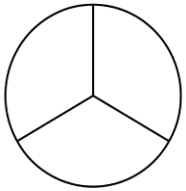	Third	$\frac{1}{3}$	0.333
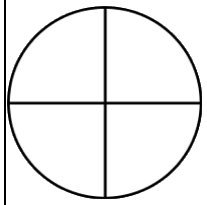	Quarter	$\frac{1}{4}$	0.25
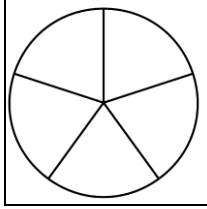	Fifth	$\frac{1}{5}$	0.2

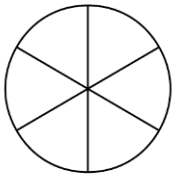	Sixth	$\frac{1}{6}$	
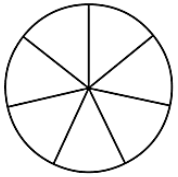	Seventh	$\frac{1}{7}$	
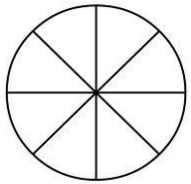	Eighth	$\frac{1}{8}$	
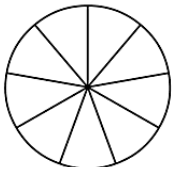	Ninth	$\frac{1}{9}$	
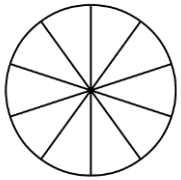	Tenth	$\frac{1}{10}$	0.1

Fractions and Equivalent decimals

Use your help sheet to complete the following chart

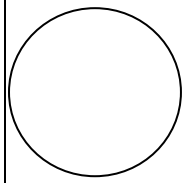	whole		
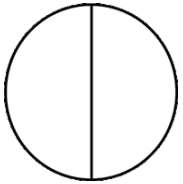	One half		
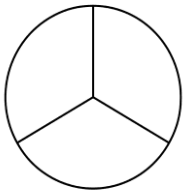	Two thirds		
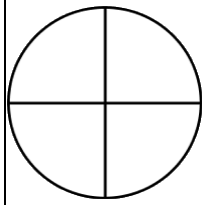	Two quarters		
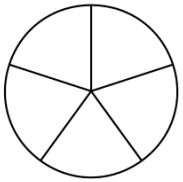	Three fifths		

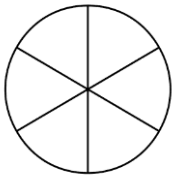	Four sixths		
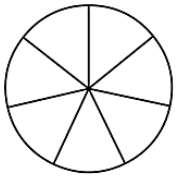	Three sevenths		
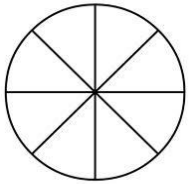	Four eighths		
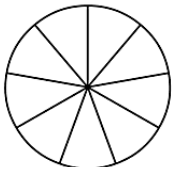	Six ninths		
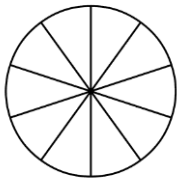	Six tenths		

Can you find any equivalent fractions?

Fractions and Equivalent decimals

Use your help sheet to complete the following chart

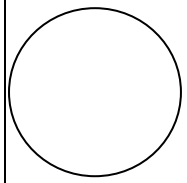			
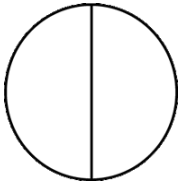			
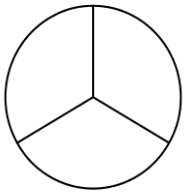			
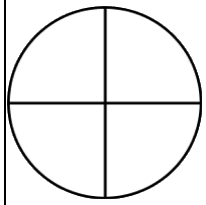			
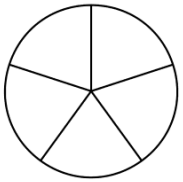			

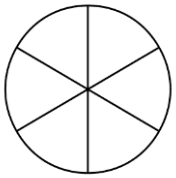			
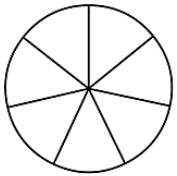			
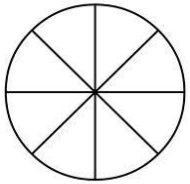			
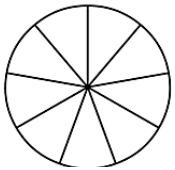			
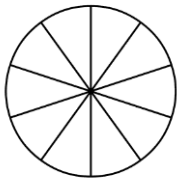			

Can you find any equivalent fractions?

Fractions and Equivalent decimals

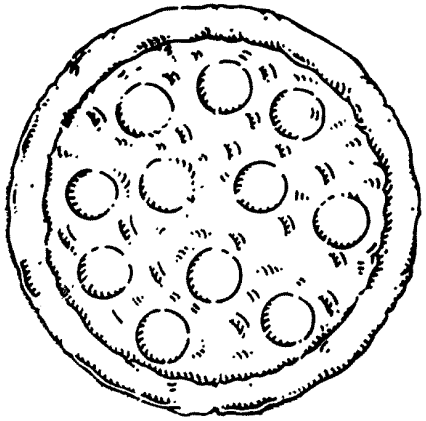

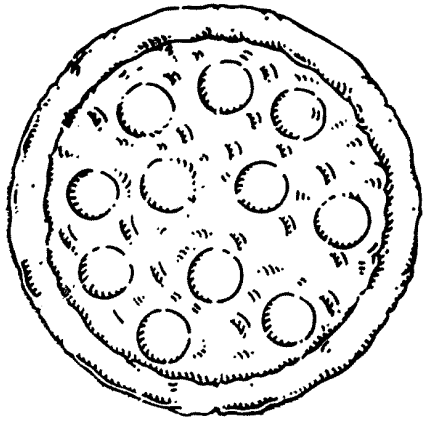

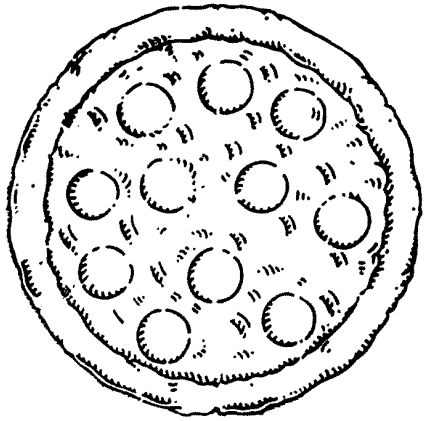

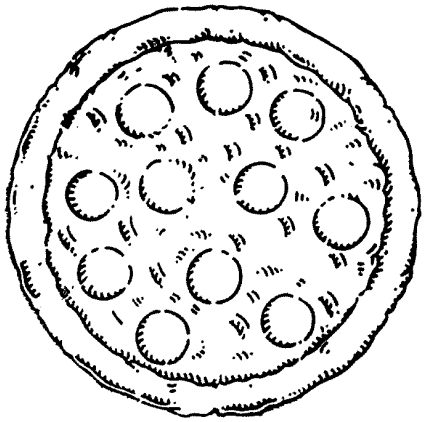

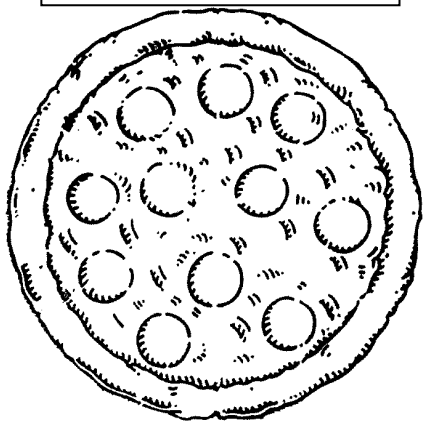

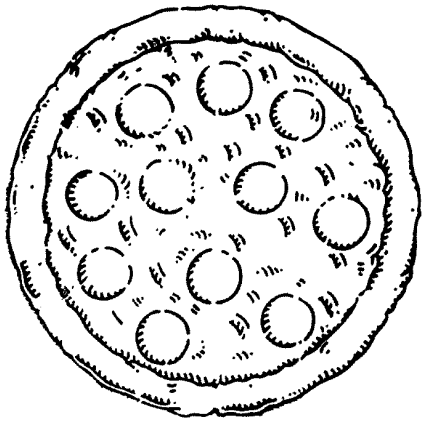

Divide the pizzas up to match the fractions

Can you find any equivalent fractions?