Minibeast I Spy and Add to 10 Answers

Count the number of each type of minibeast picture needed in the addition number sentence. Write the numbers in the boxes to create and solve an addition number sentence.

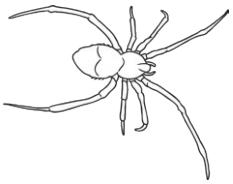

9 + 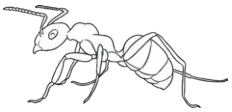 1 = 10

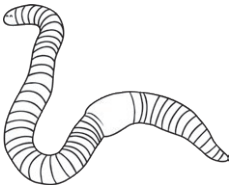

4 + 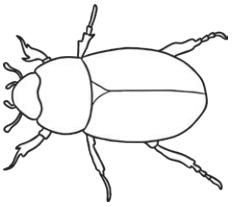 2 = 6

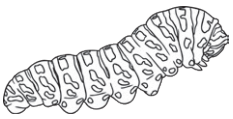

5 + 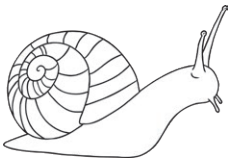 3 = 8

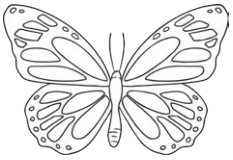

7 + 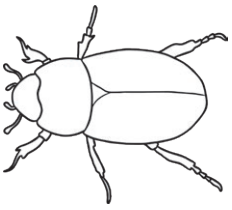 2 = 9

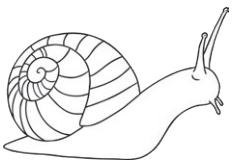

3 + 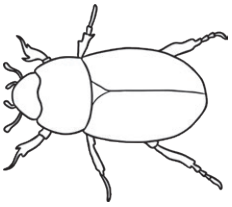 2 = 5