Halves and Quarters **Fractions**

Find the fractions of these numbers. Draw pictures to show your thinking. Here is an example:

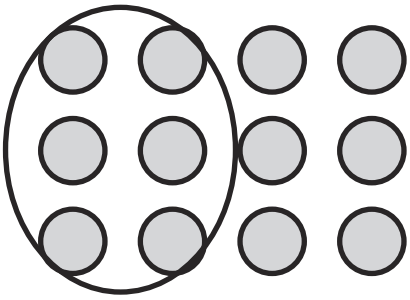

$\frac{1}{2}$ of 12 = 6

Now it's your turn!

$\frac{1}{2}$ of 8 =

$\frac{1}{4}$ of 12 =

$\frac{1}{4}$ of 24 =

$\frac{1}{4}$ of 20 =

$\frac{1}{2}$ of 14 =

$\frac{1}{2}$ of 18 =

$\frac{1}{4}$ of 32 =

$\frac{1}{2}$ of 24 =

Halves and Quarters **Fractions Answers**

$\frac{1}{2}$ of 8 = 4

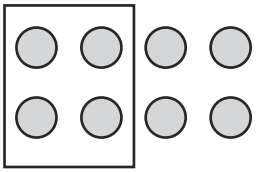

$\frac{1}{2}$ of 14 = 7

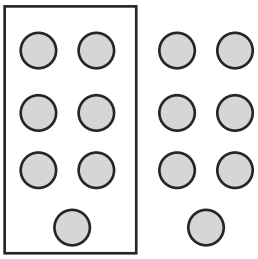

$\frac{1}{4}$ of 12 = 3

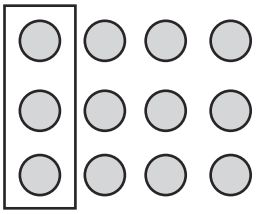

$\frac{1}{2}$ of 18 = 9

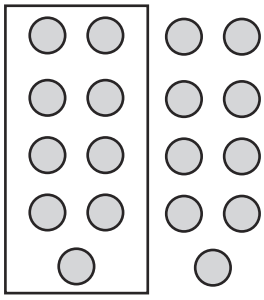

$\frac{1}{4}$ of 24 = 6

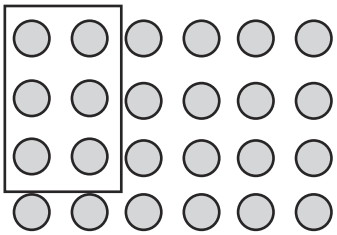

$\frac{1}{4}$ of 32 = 8

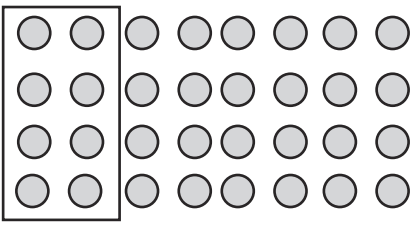

$\frac{1}{4}$ of 20 = 5

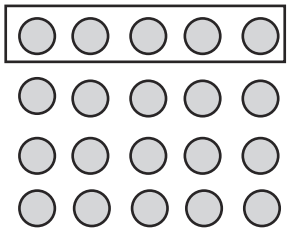

$\frac{1}{2}$ of 24 = 12

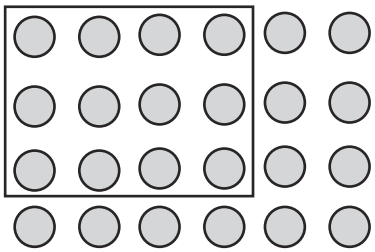