Chinese Dominoes

Use the dominoes to write the addition sentence and answer.

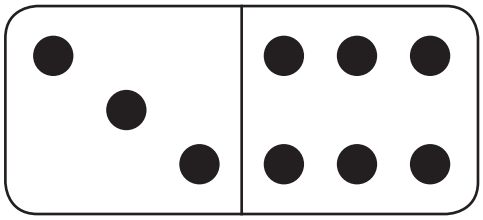

__ + __ = __

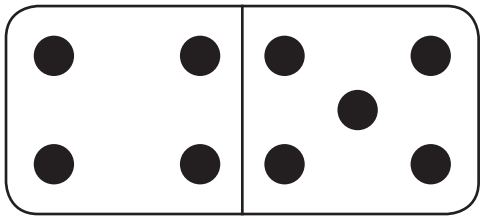

__ + __ = __

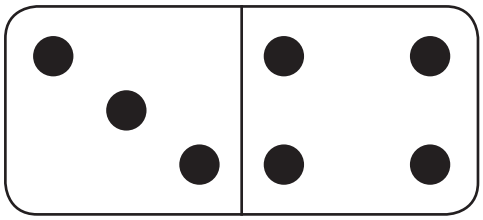

__ + __ = __

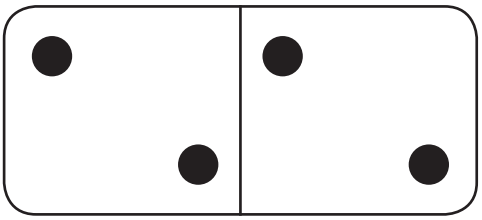

__ + __ = __

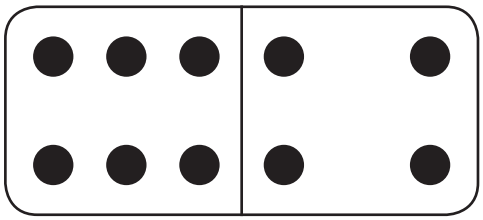

__ + __ = __

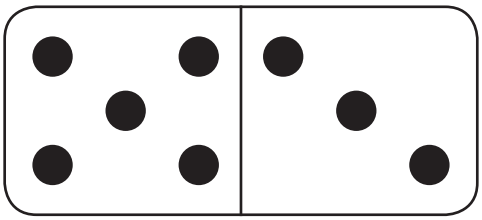

__ + __ = __

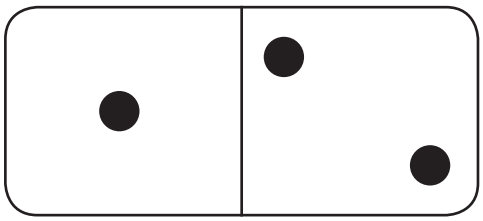

__ + __ = __

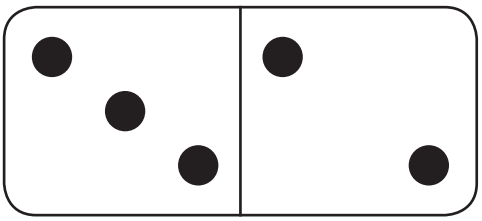

__ + __ = __

Chinese Dominoes - **Answers**

Use the dominoes to write the addition sentence and answer.

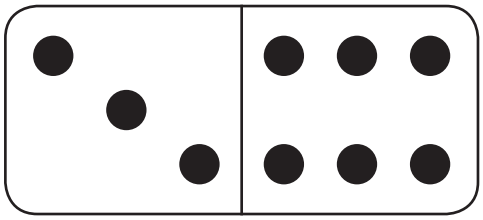

3 + 6 = 9

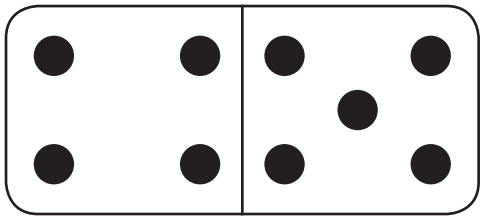

4 + 5 = 9

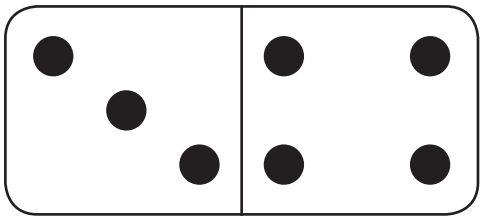

3 + 4 = 7

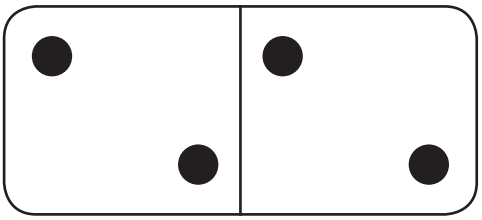

2 + 2 = 4

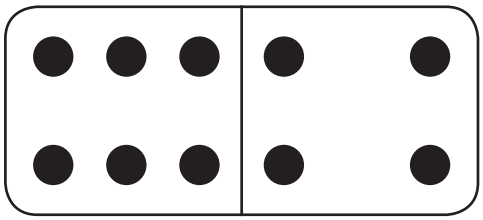

6 + 4 = 10

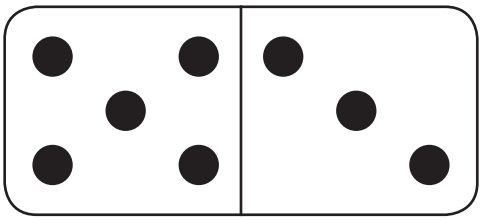

5 + 3 = 8

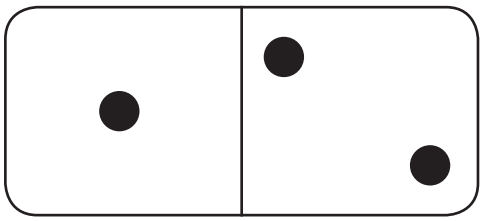

1 + 2 = 3

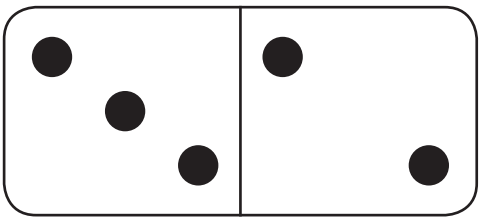

3 + 2 = 5